Count These Things

Count each of these things and write in the number.

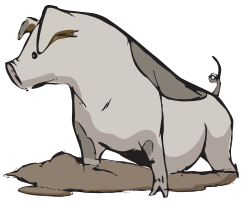

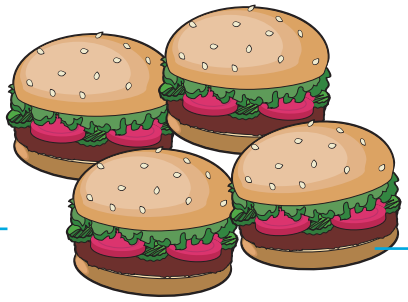

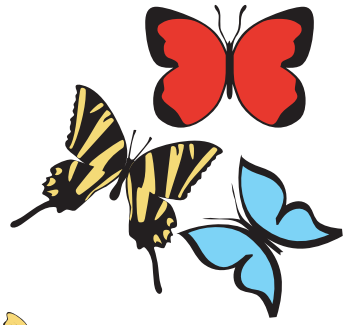

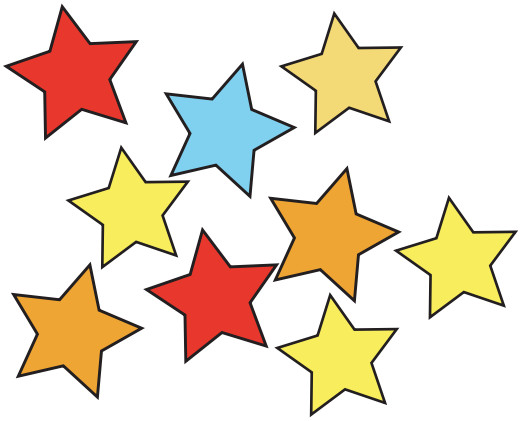

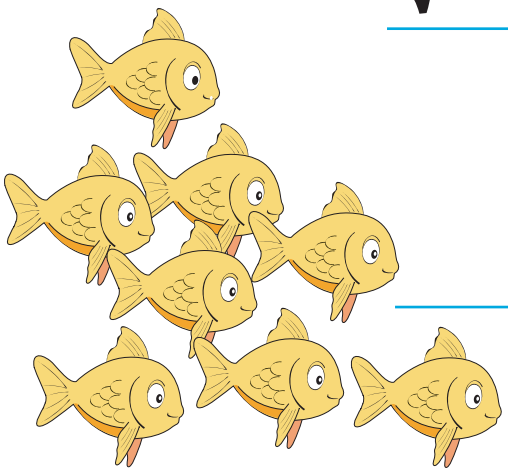

Now draw a line from each of these things to their number below them.

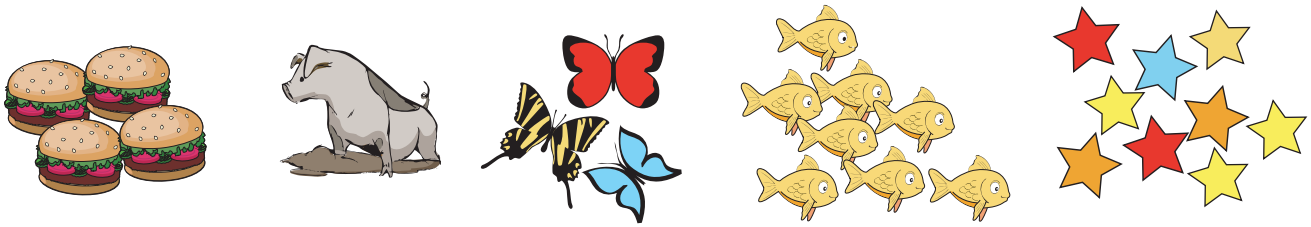

1 2 3 4 5 6 7 8 9

© ThuVienTiengAnh.Com