Counting Numbers Backwards

Count from the highest to the lowest numbers and write in the missing numbers.

25	24		22	21
20				
15	14			11
	9		7	
	4			1

© ThuVienTiengAnh.Com