Counting Kitties

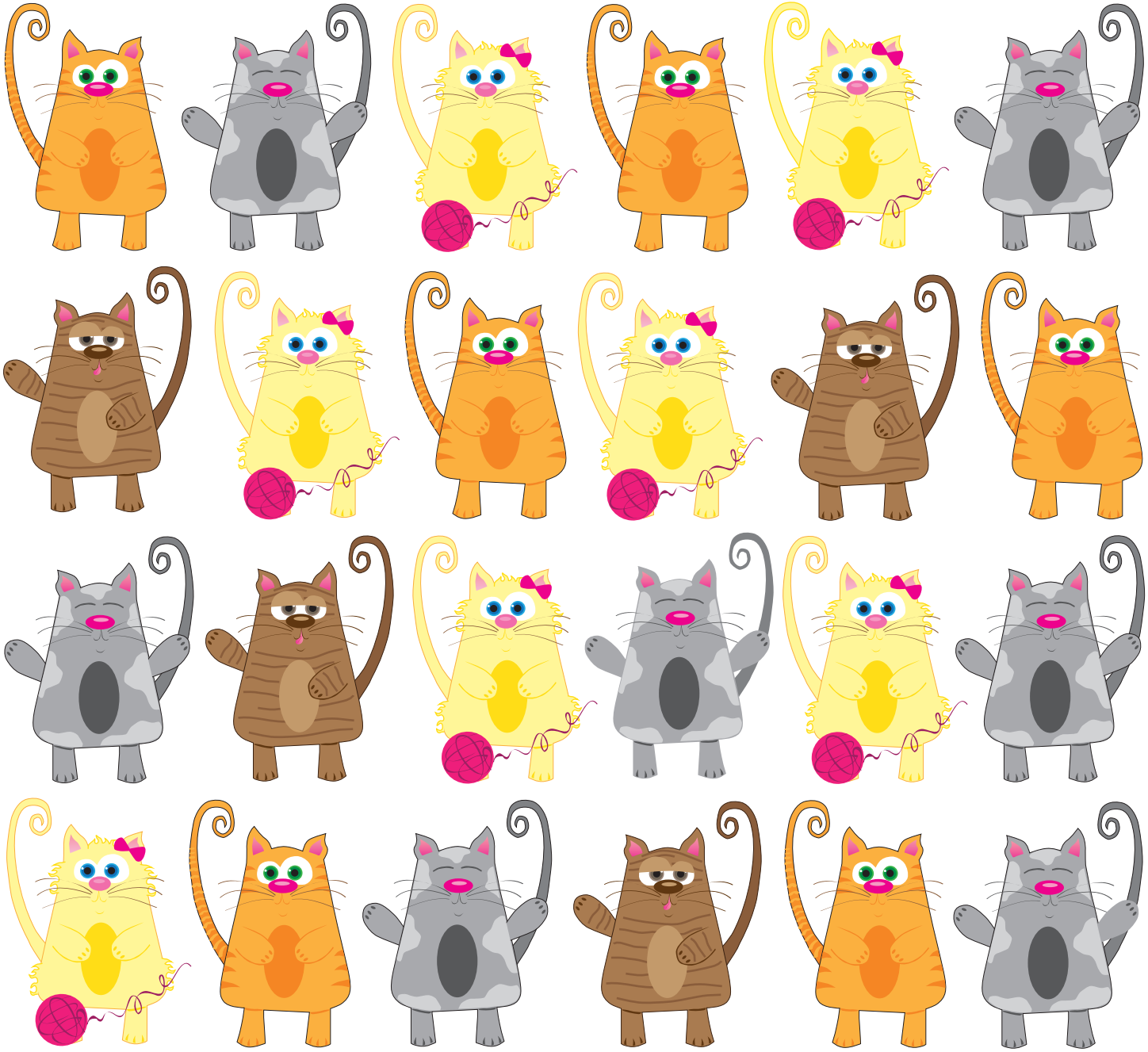

Count how many of each kitty there are and write down your answers.

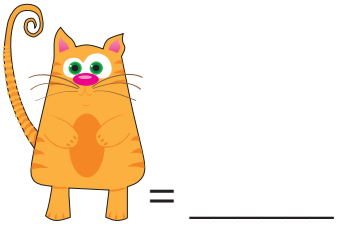 = _____

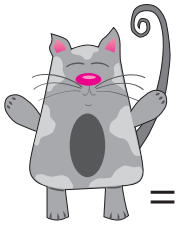 = _____

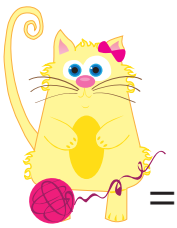 = _____

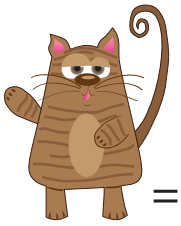 = _____

© ThuVienTiengAnh.Com