Counting Pennies

with Chris and Yannick

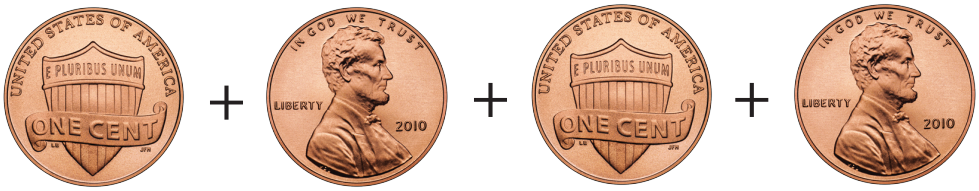

One penny is equal to 1cent.

+ + + = 4 cents

Add together Chris and Yannick's pennies and write down your answer.

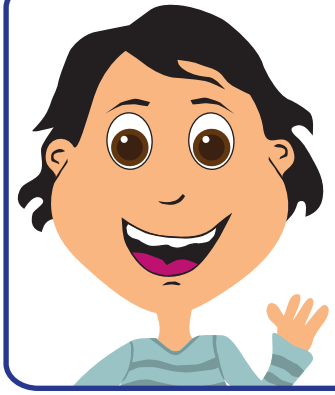

Chris's pennies

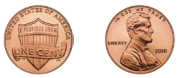

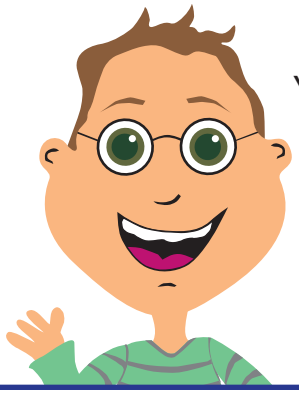

Yannick's pennies

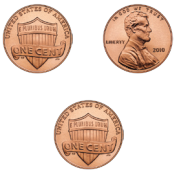

= _____ cents

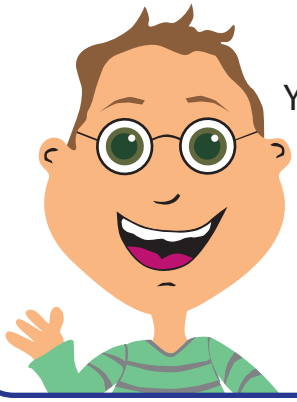

Yannick's pennies

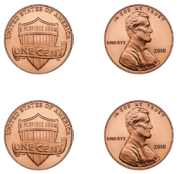

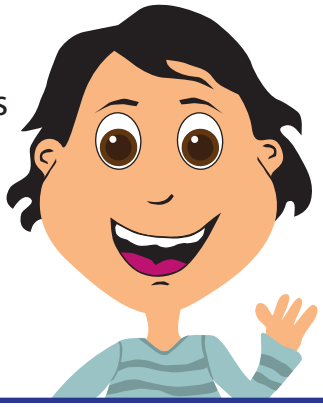

Chris's pennies

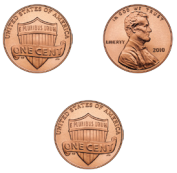

= _____ cents

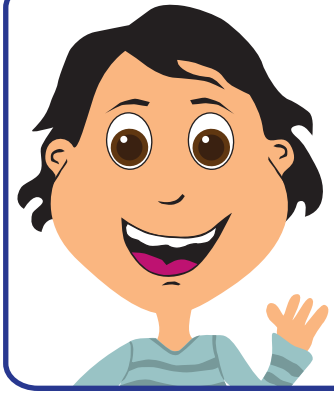

Chris's pennies

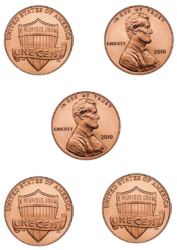

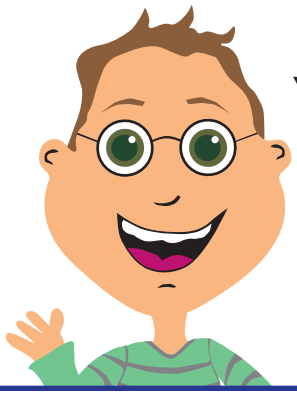

Yannick's pennies

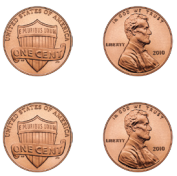

= _____ cents

Bonus: If you add together ALL the pennies you see on the page, how many cents are there?

_____ cents

© ThuVienTiengAnh.Com