Count the Slices
Greater Than or Less Than?

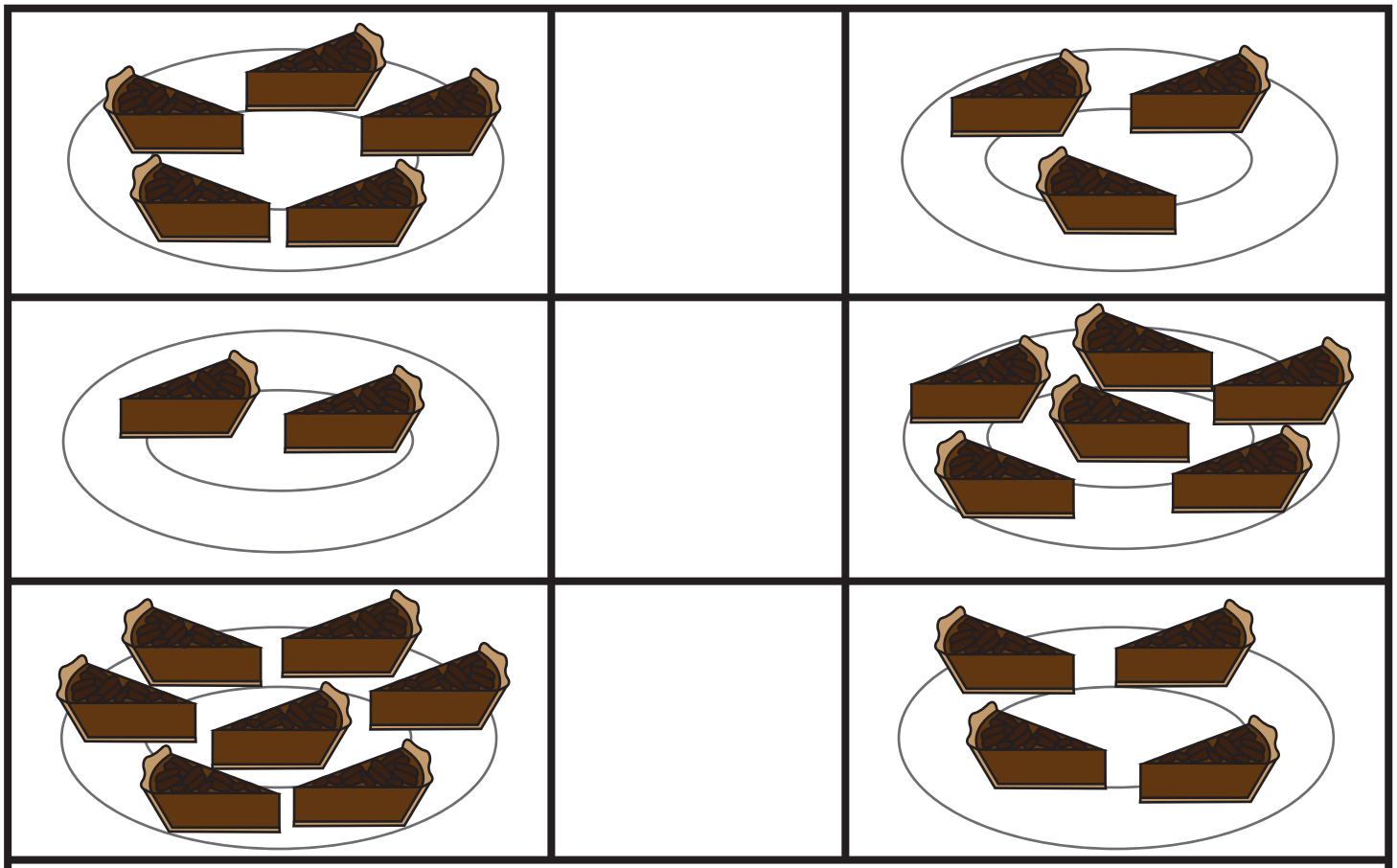

It's time for a little pecan pie! Count the slices of pie on each plate. Is the first group greater than or less than the second group? Draw in the greater than or less than symbol to show your answer.

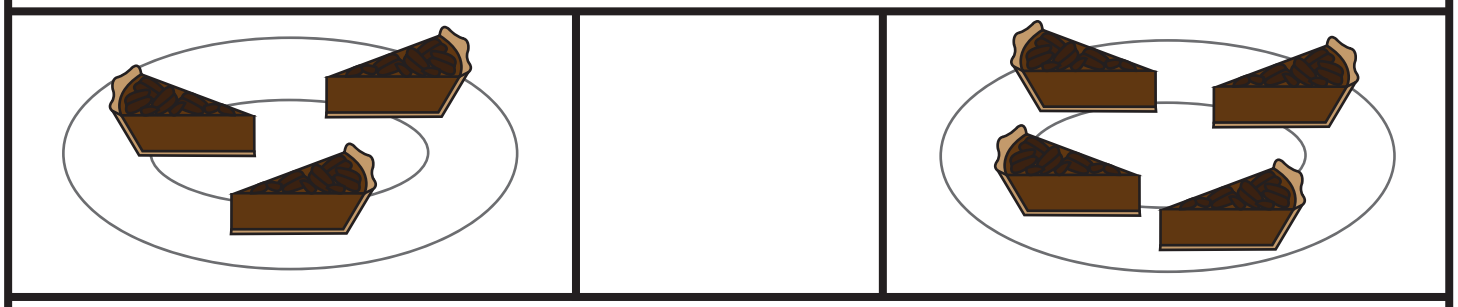

Bonus:
After drawing in the correct symbol, write a sentence using the phrase *less than*.

© ThuVienTiengAnh.Com