Count by Twos

Fill in the missing numbers on the bubbles.

2	4	6	____
____	____	____	16
____	____	____	____
____	____	____	32

If there were three more bubbles, what number would be on the last bubble? ____

© ThuVienTiengAnh.Com