# Count and Add

Count the vegetables in each group.
You can add or count them all together.
Don't forget to write the number and show how many.

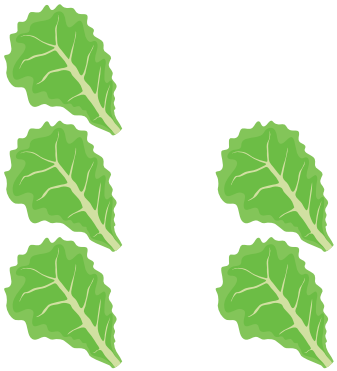

3 + 2 = 5

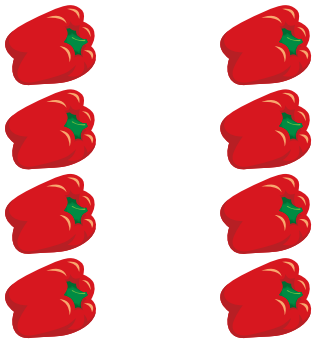

4 + 4 = _____

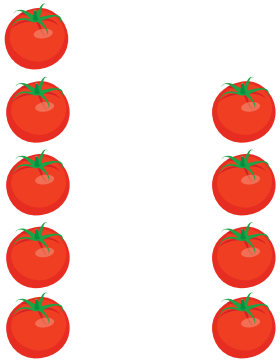

5 + 4 = _____

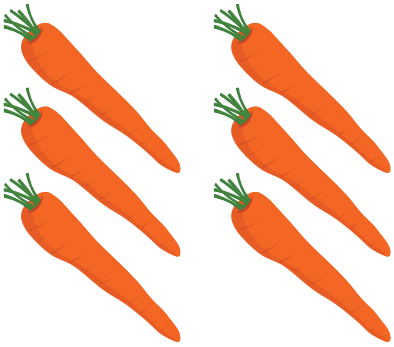

3 + 3 = _____

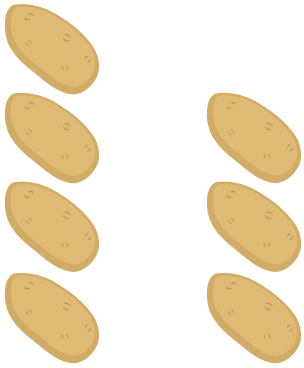

4 + 3 = _____

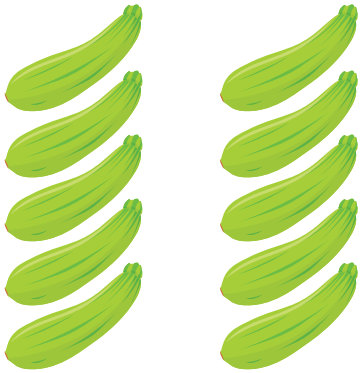

5 + 5 = _____

© ThuVienTiengAnh.Com