How Many Are Left?

Count how many pictures are in each box.
Trace each **X** to cross out the correct number of pictures. Count how many are left and write the number down.

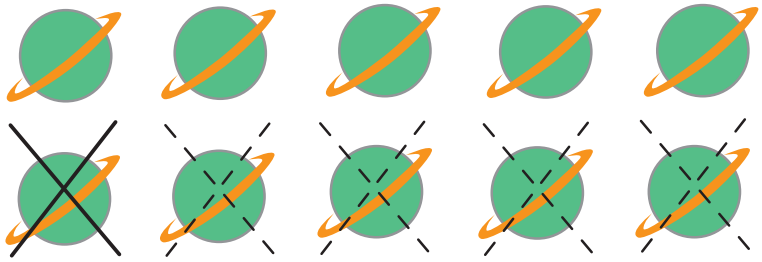	10 - 5 =
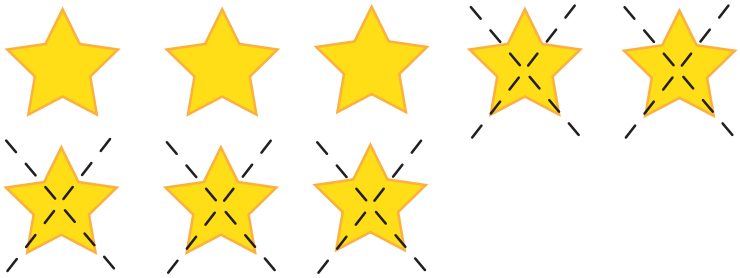	8 - 5 =
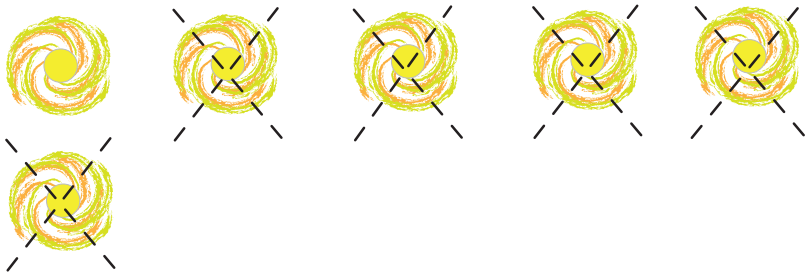	6 - 5 =
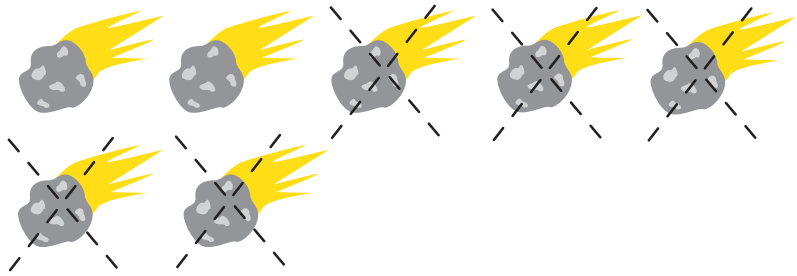	7 - 5 =
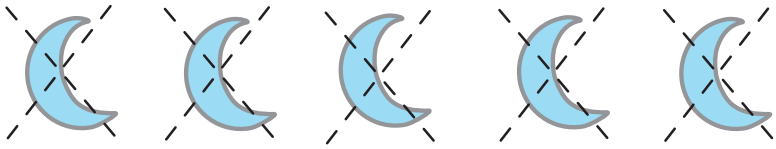	5 - 5 =

© ThuVienTiengAnh.Com