Math Addition

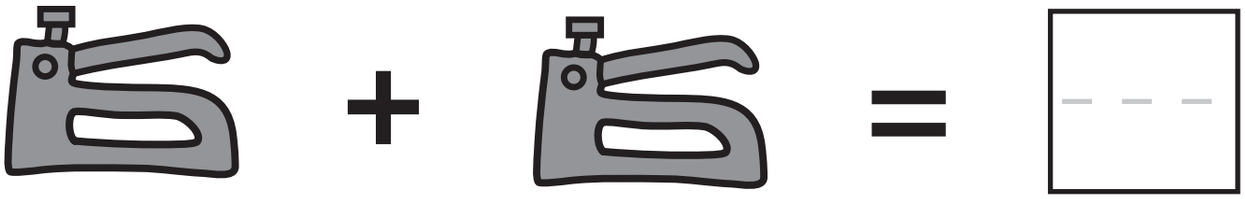

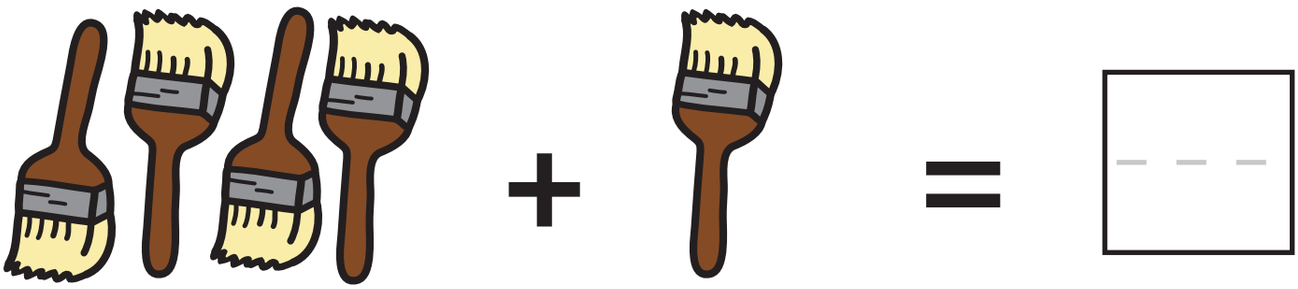

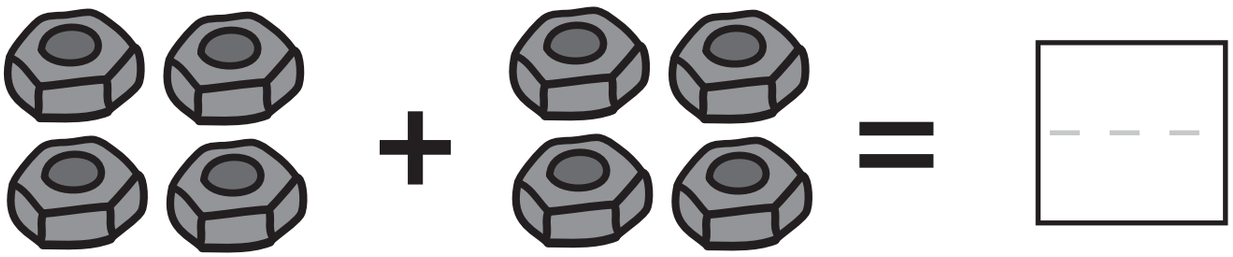

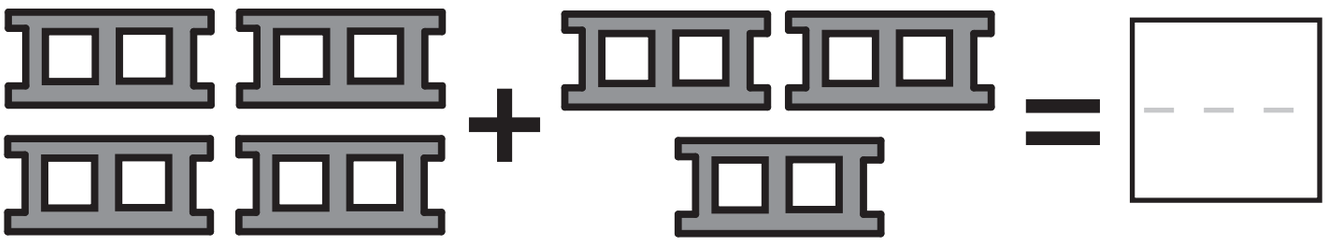

Count up the tools to complete each addition problem.
Write your answer in the box.

© ThuVienTiengAnh.Com