Math Subtraction

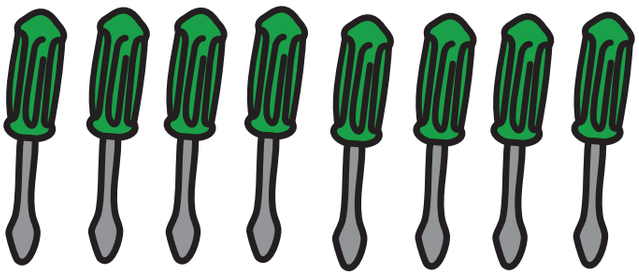

Count the tools. Then cross out the number of tools to subtract them. Write your answer in the box.

8 - 4 =

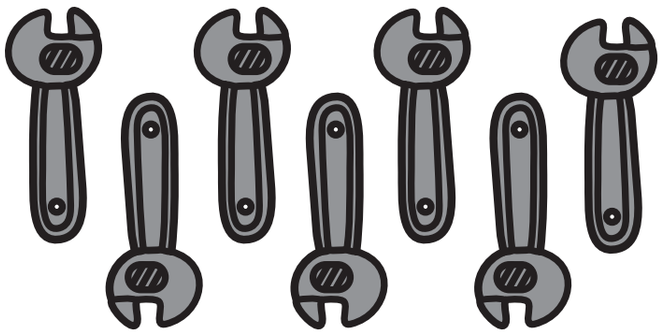

7 - 2 =

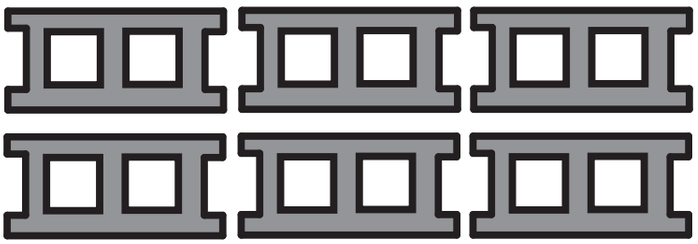

6 - 3 =

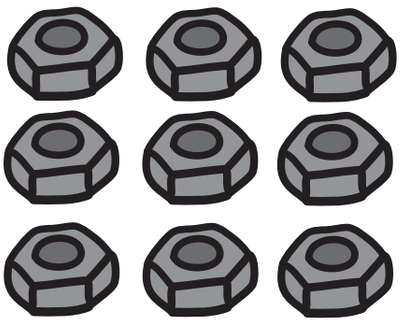

9 - 2 =

© ThuVienTiengAnh.Com