Math Subtraction

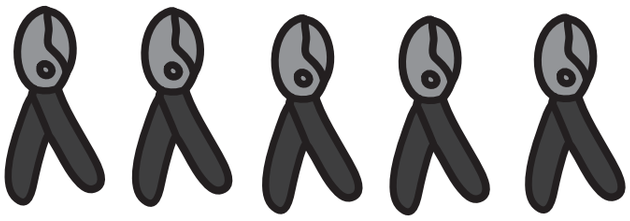

Count the tools. Then cross out the number of tools to subtract them. Write your answer in the box.

5 - 4 = ☐

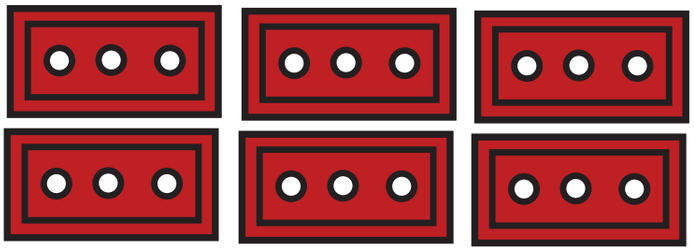

6 - 3 = ☐

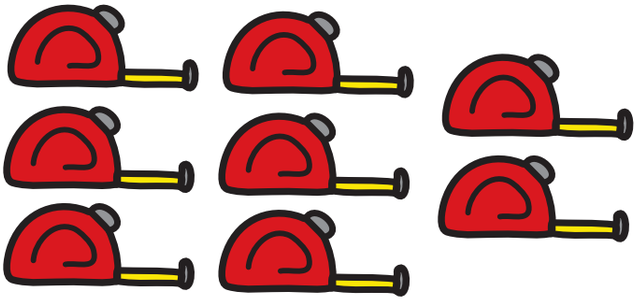

8 - 2 = ☐

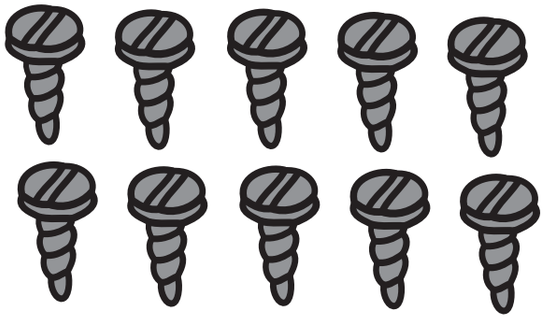

10 - 5 = ☐

© ThuVienTiengAnh.Com