Math Subtraction

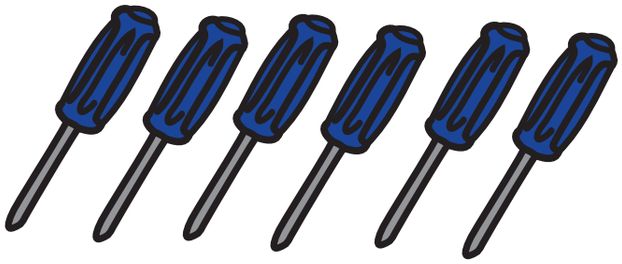

Count the tools. Then cross out the number of tools to subtract them. Write your answer in the box.

6 - 2 =

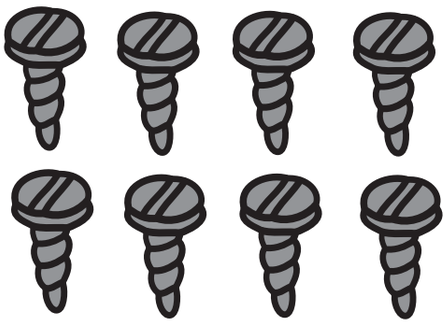

8 - 5 =

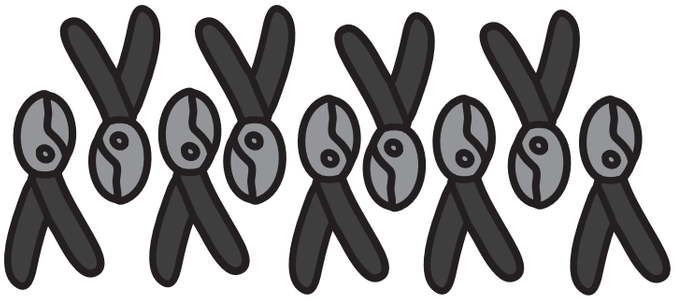

9 - 2 =

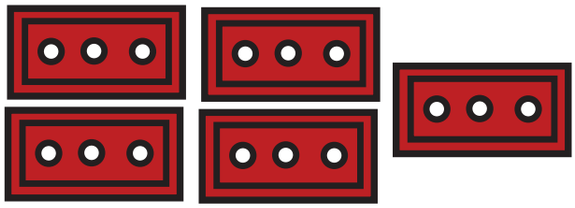

5 - 1 =

© ThuVienTiengAnh.Com