Math Subtraction

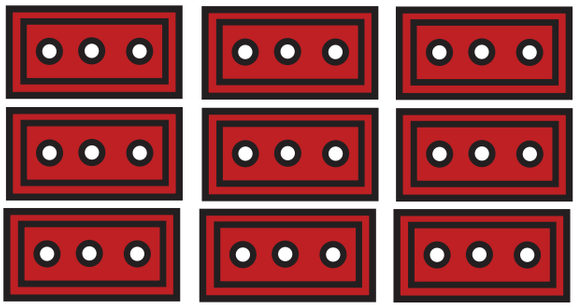

Count the tools. Then cross out the number of tools to subtract them. Write your answer in the box.

9 - 3 =

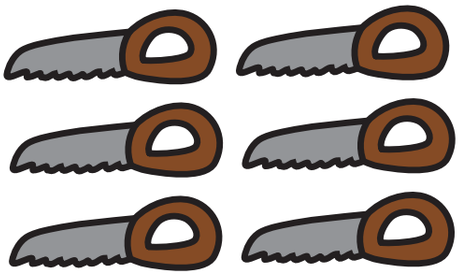

6 - 1 =

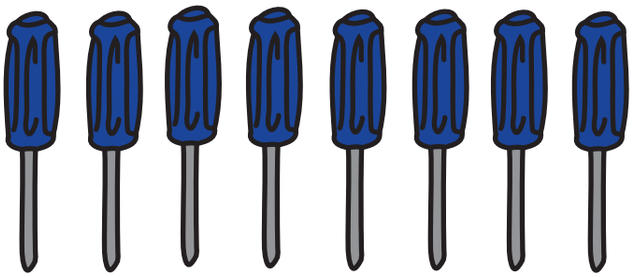

8 - 7 =

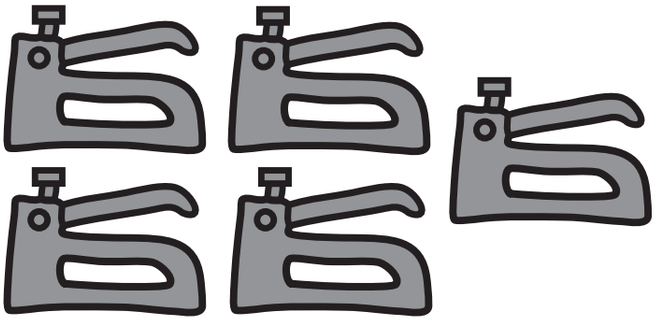

5 - 2 =

© ThuVienTiengAnh.Com