# Math Subtraction

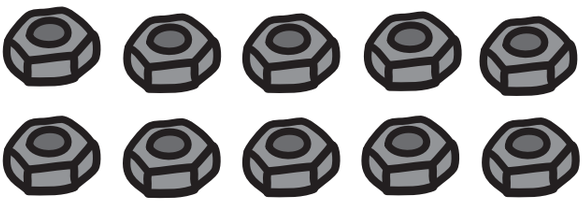

Count the tools. Then cross out the number of tools to subtract them. Write your answer in the box.

10 - 2 =

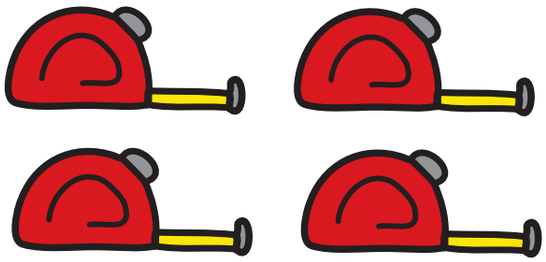

4 - 2 =

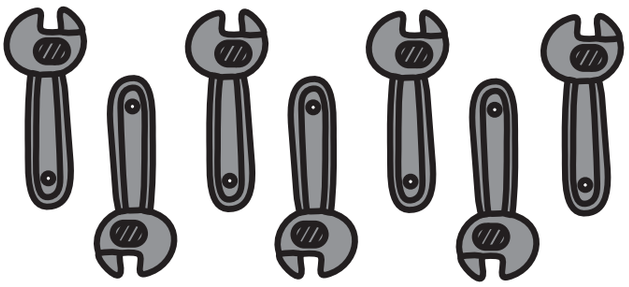

7 - 1 =

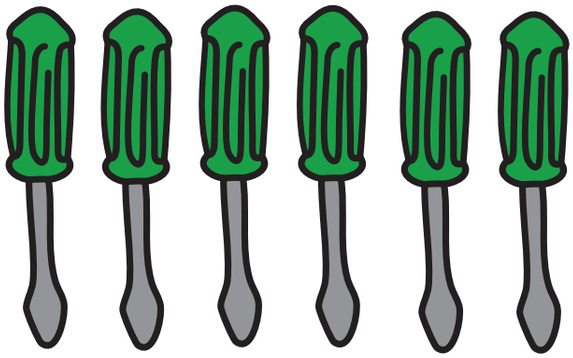

6 - 2 =

© ThuVienTiengAnh.Com