Find Your Way Through the Construction Site

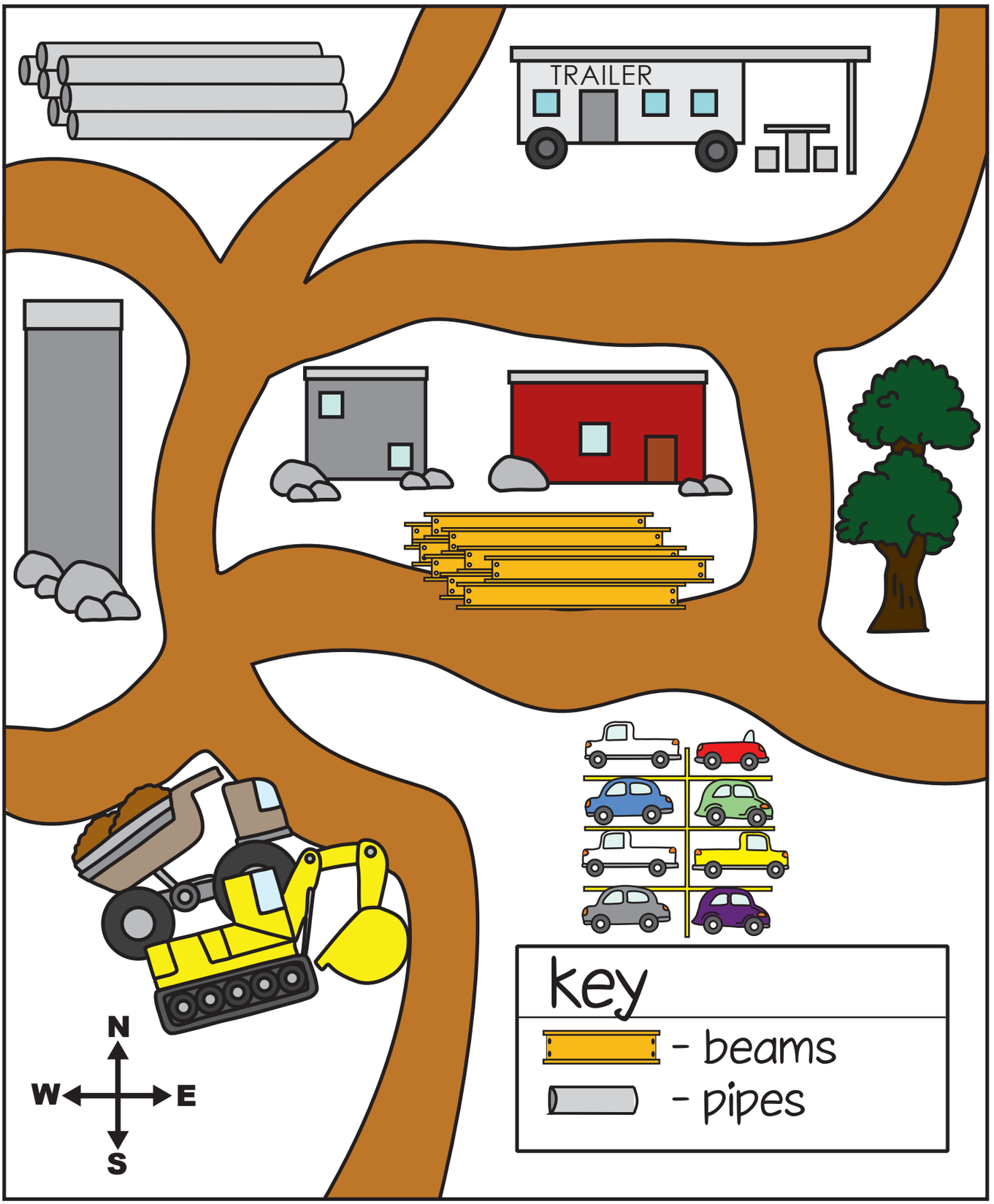

Answer the questions about the construction site map below.

© ThuVienTiengAnh.Com

Find Your Way Through the Construction Site

Answer the questions about the construction site.

How many beams can you count on the construction site?

Identify the *compass*. What do N, S, E, W stand for?

If you walk from the parking lot to the trailer, which direction are you going?

How many pipes can you count on the construction site?

What direction do you go to get from the trees to the pile of beams?

Identify the *key*. What is the purpose of a key?

© ThuVienTiengAnh.Com