Comparing Numbers: Fly Away with Me!

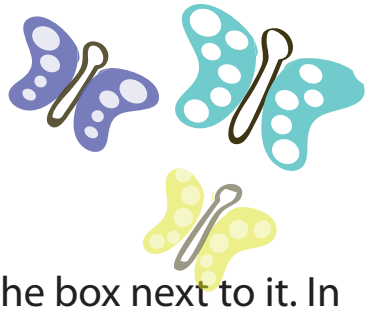

Count the number of spots on each butterfly. Write the number in the box next to it. In the circle, write < or > to show which butterfly has more spots.

< means **less** than
> means **greater** than

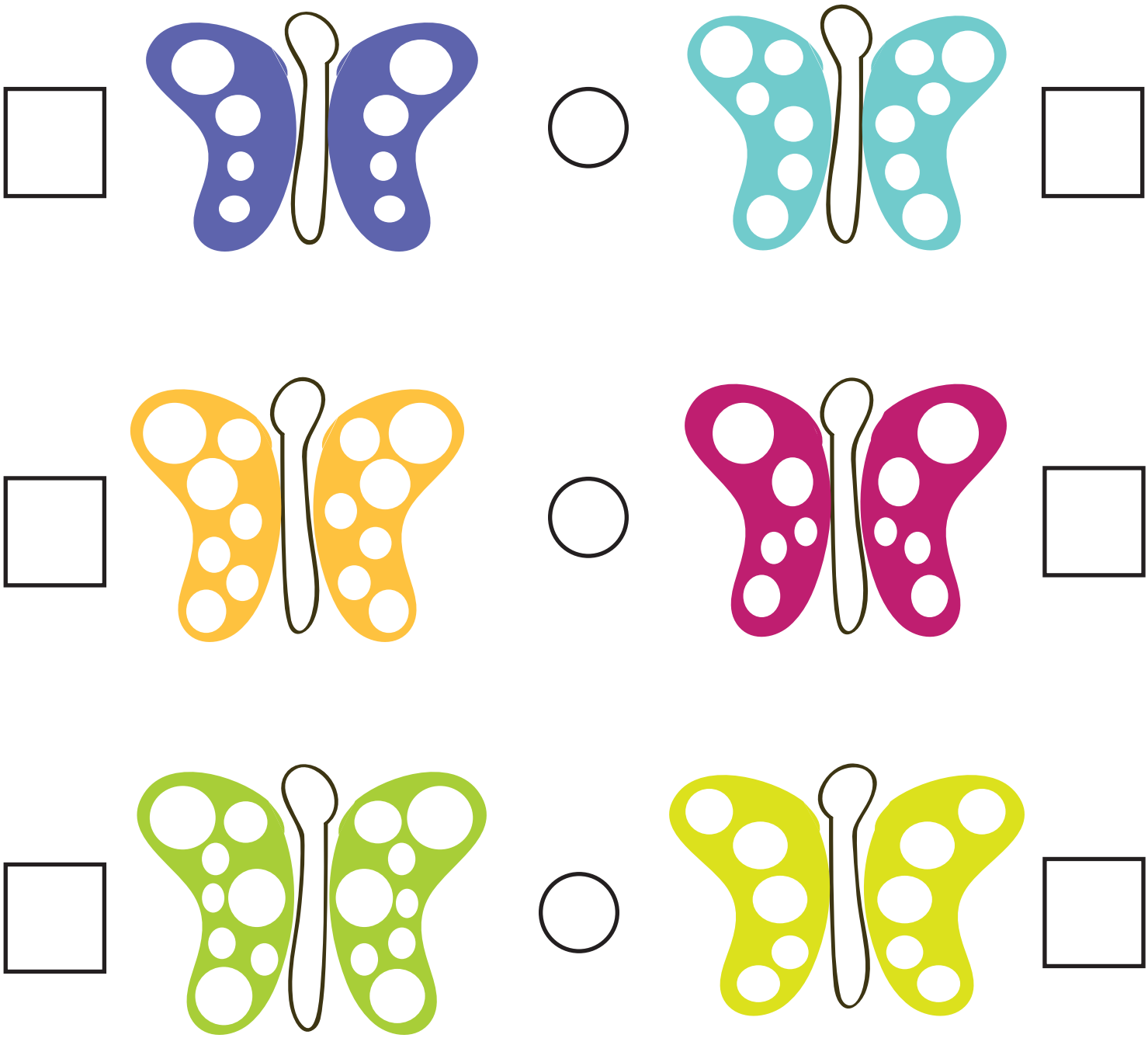

Bonus: Which set of butterflies has the most spots when added together? Color their spots in.

© ThuVienTiengAnh.Com