Name: _____ Date: _____

Comparing Fractions Check-in

Compare the shaded areas and write a >,<, or = in the circle.

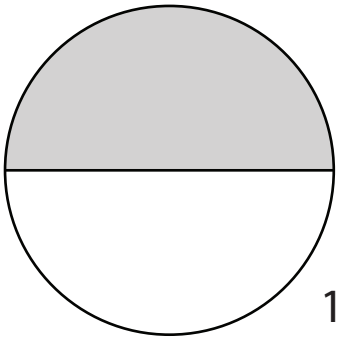

1/2

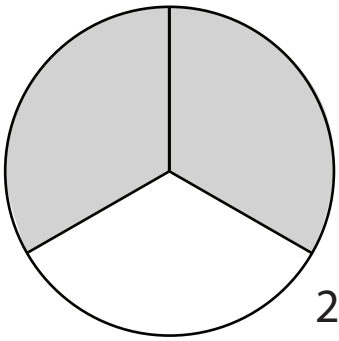

2/3

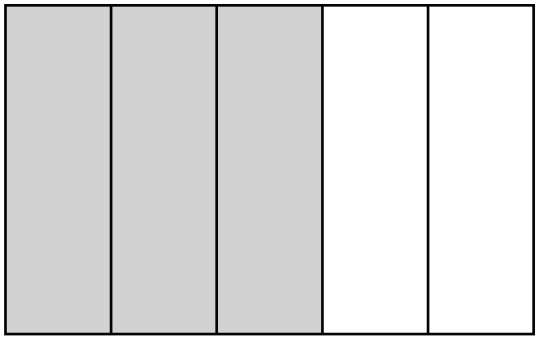

3/5

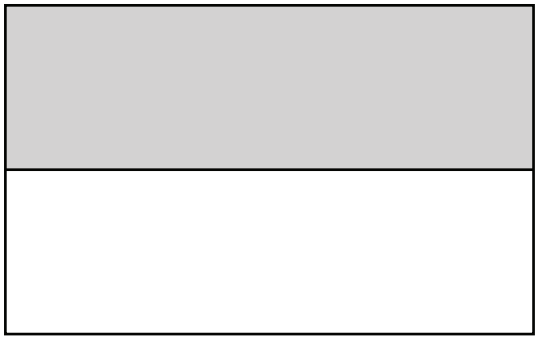

1/2

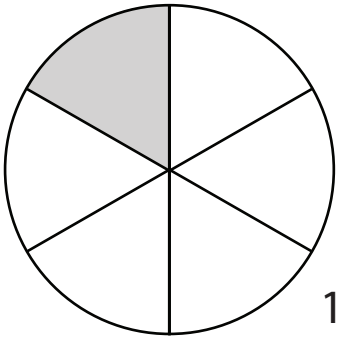

1/6

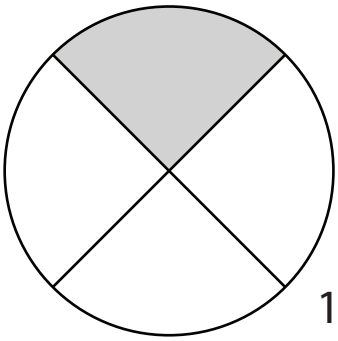

1/4

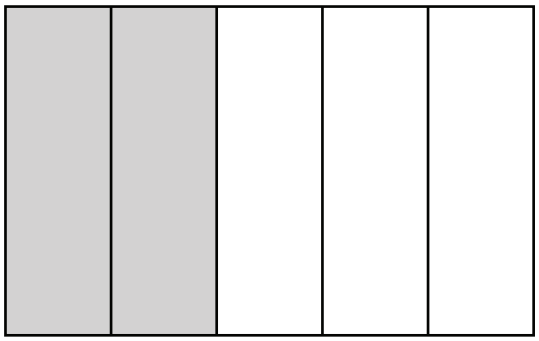

2/5

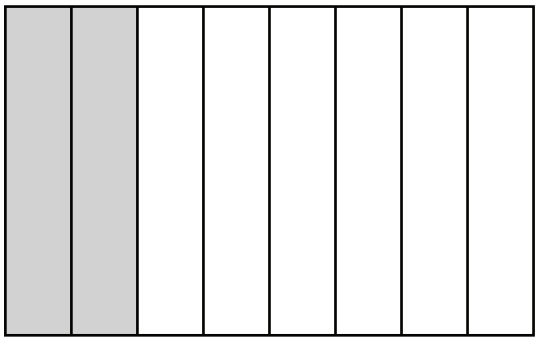

2/8

© ThuVienTiengAnh.Com

Name: _____ Date: _____

Comparing Fractions Check-in

Compare the shaded areas and write a >,<, or = in the circle.

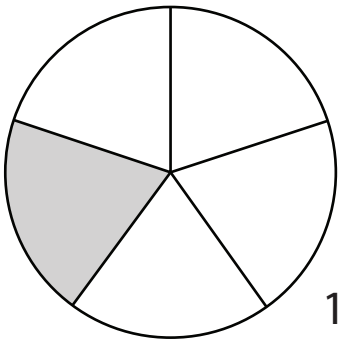

1/5

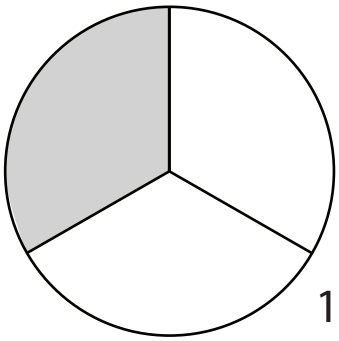

1/3

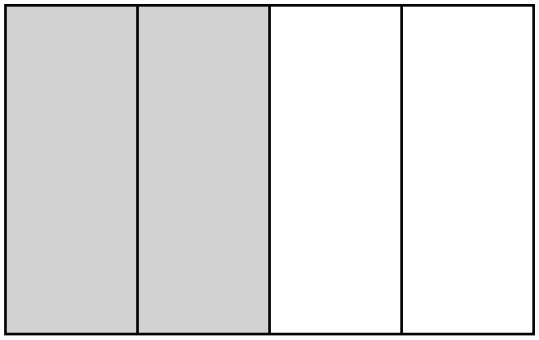

2/4

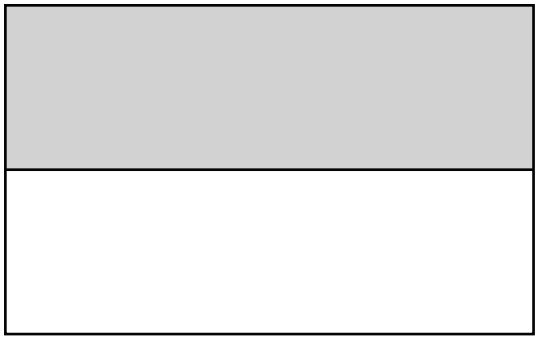

1/2

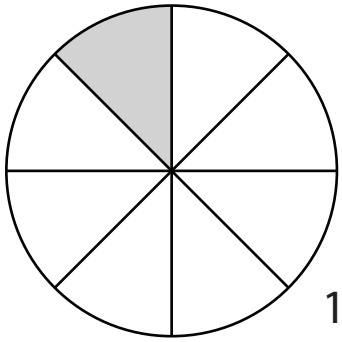

1/8

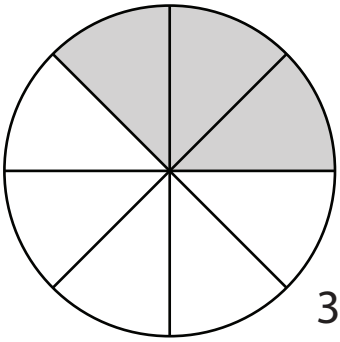

3/8

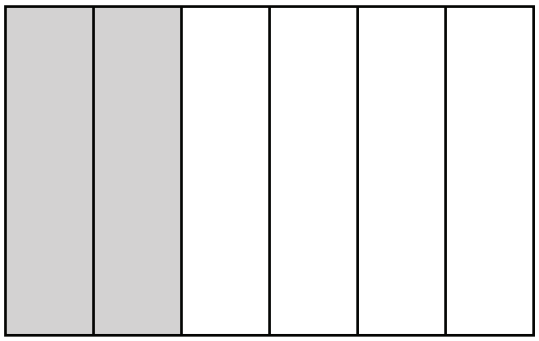

2/6

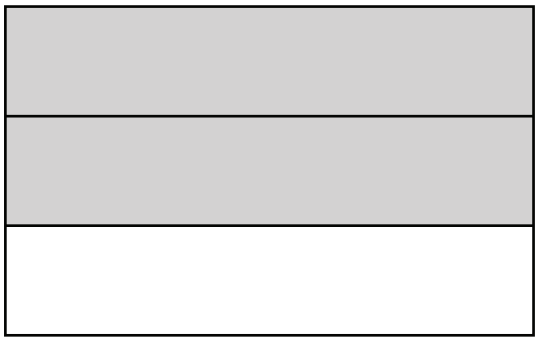

1/3

© ThuVienTiengAnh.Com