How Many Coins Do You Need?

How many of each coin do you need to make up the correct price?
Hint: there is more than one answer for each problem!

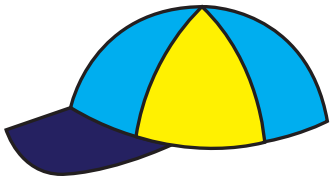

$1.34

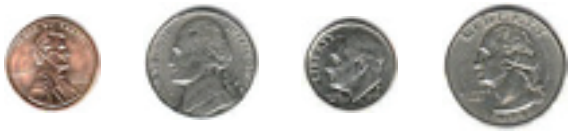

____ ____ ____ ____

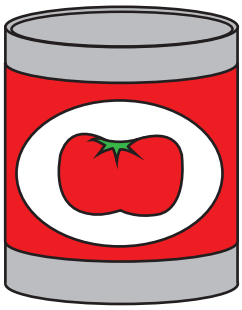

$0.92

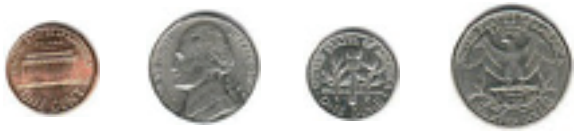

____ ____ ____ ____

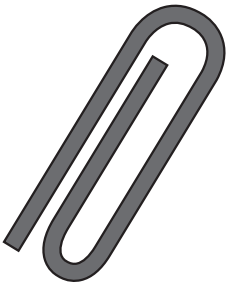

$0.46

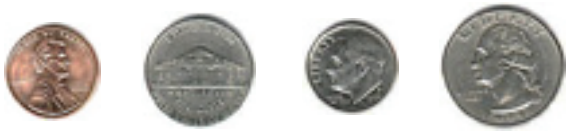

____ ____ ____ ____

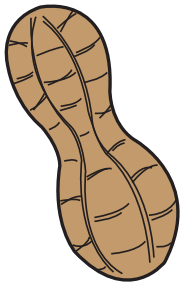

$0.27

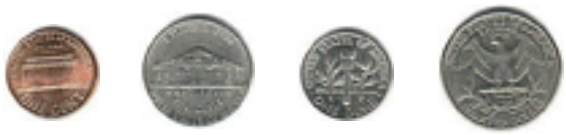

____ ____ ____ ____

© ThuVienTiengAnh.Com