Name _____ Date _____

Clock Work #9

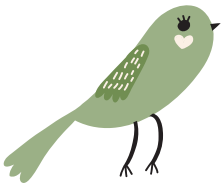

Write in the times shown on each clock below.

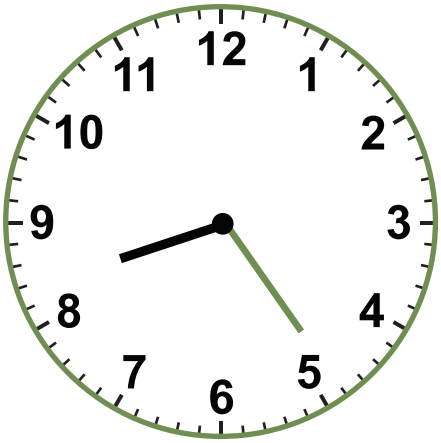

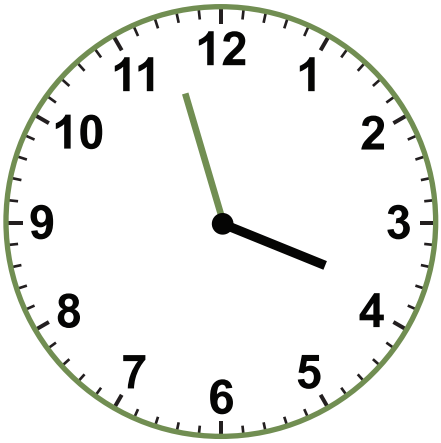

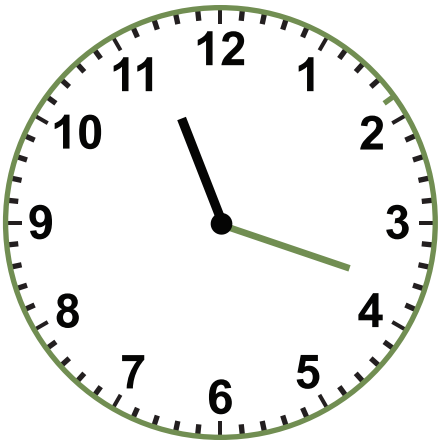

_____ _____ _____

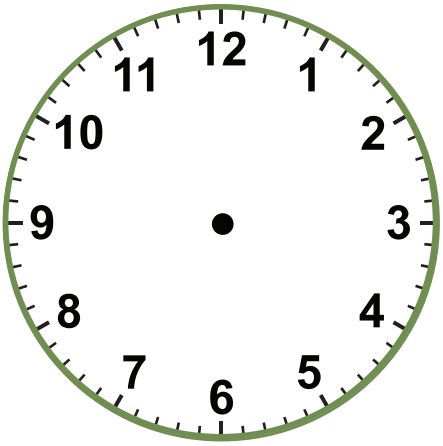

Draw the hands on each clock to show the times below.

4:11

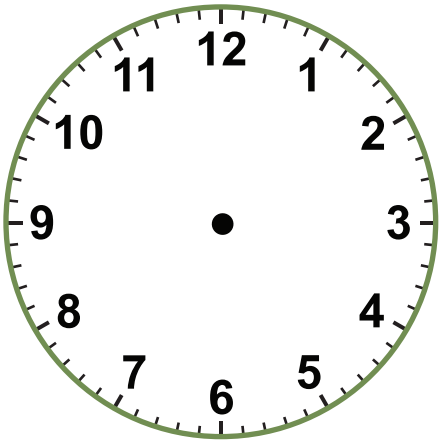

9:36

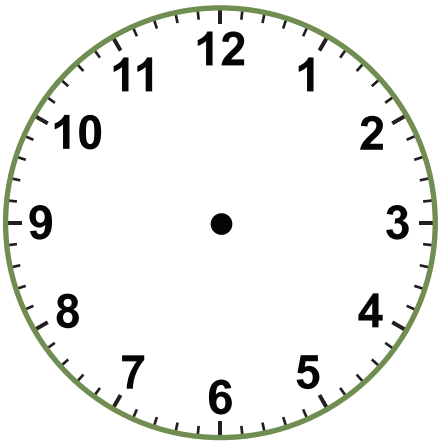

12:54

© ThuVienTiengAnh.Com