Name _____ Date _____

Clock Work #4

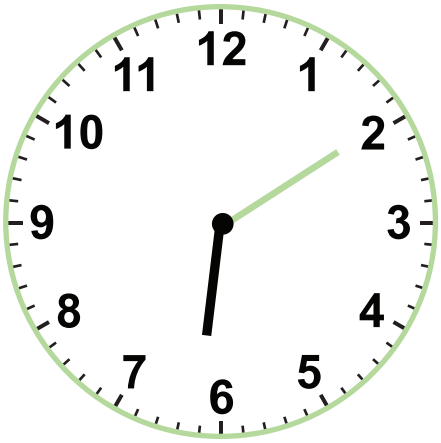

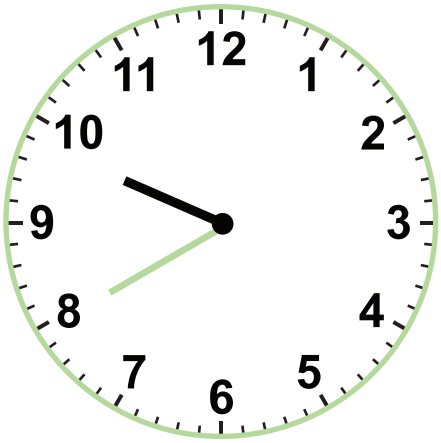

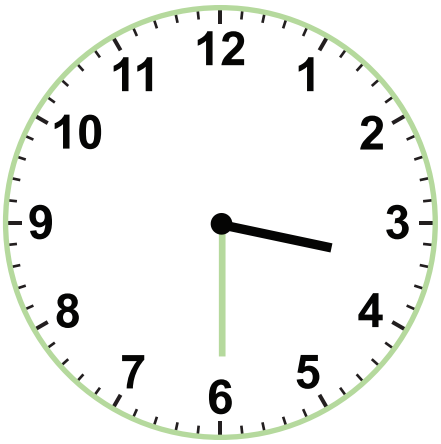

Write in the times shown on each clock below.

_____ _____ _____

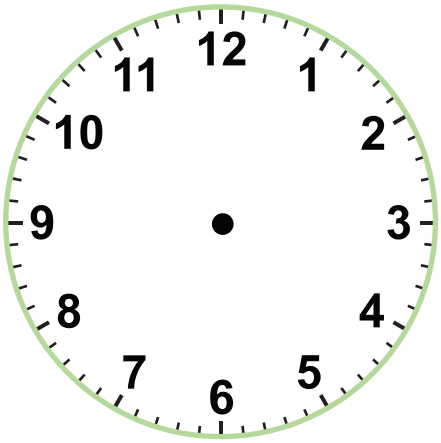

Draw the hands on each clock to show the times below.

11:50

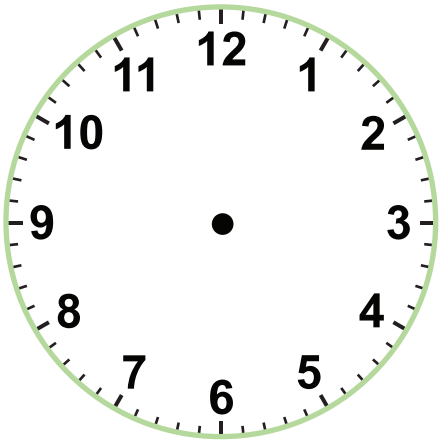

5:45

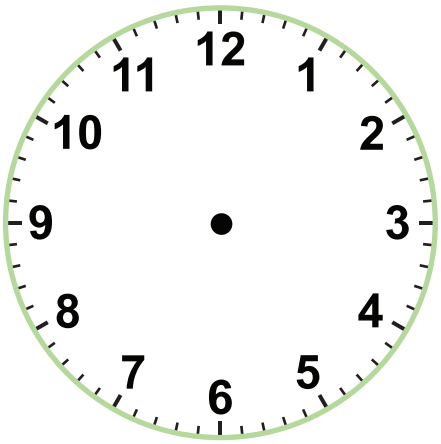

7:05

© ThuVienTiengAnh.Com