Name _____ Date _____

Clock Work #3

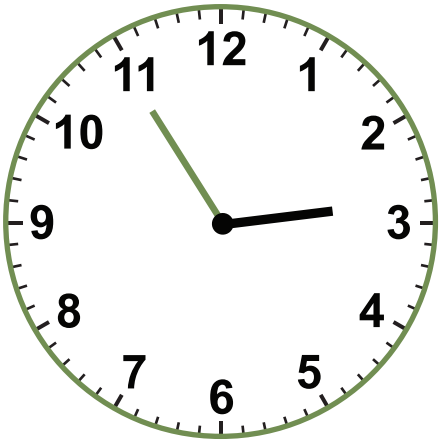

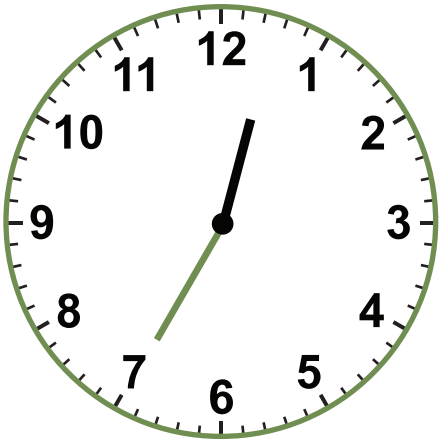

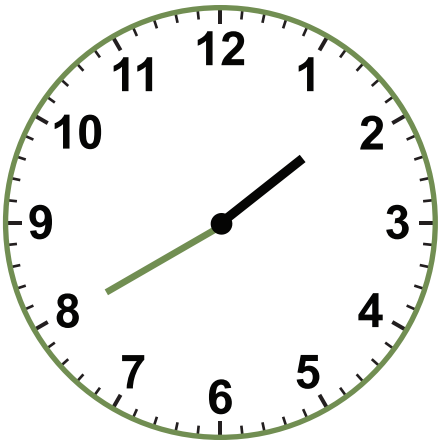

Write in the times shown on each clock below.

_____ _____ _____

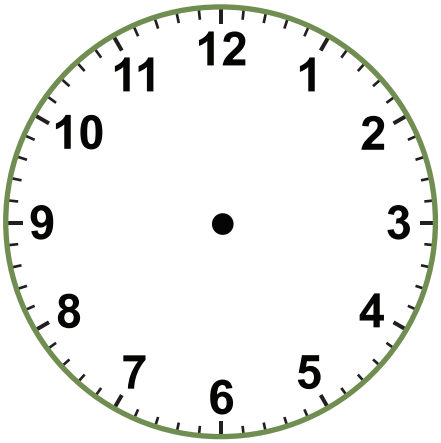

Draw the hands on each clock to show the times below.

3:25

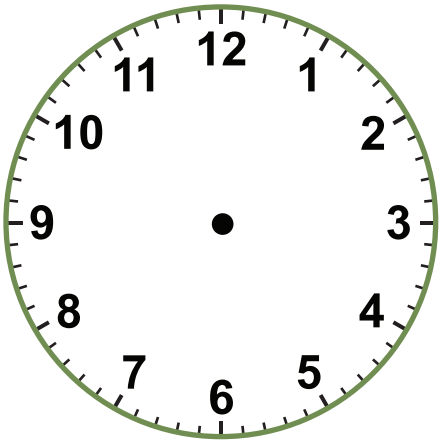

9:10

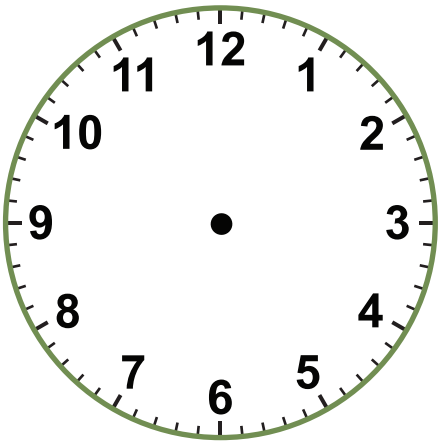

1:40

© ThuVienTiengAnh.Com