Name _____ Date _____

Clock Work #2

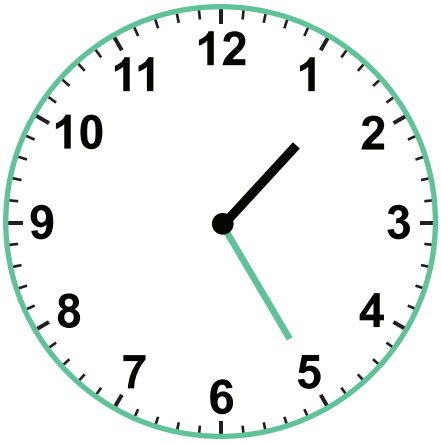

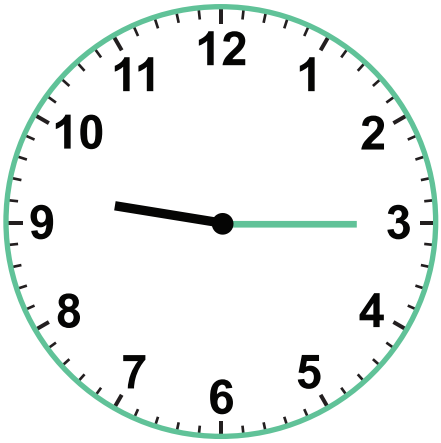

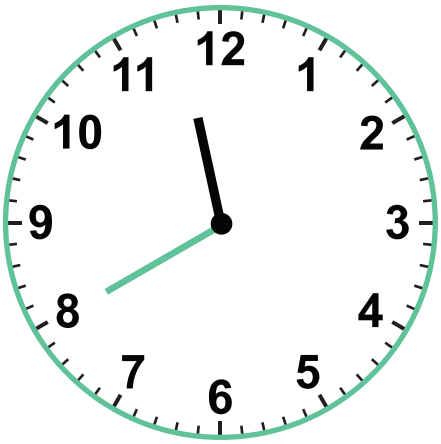

Write in the times shown on each clock below.

_____ _____ _____

Draw the hands on each clock to show the times below.

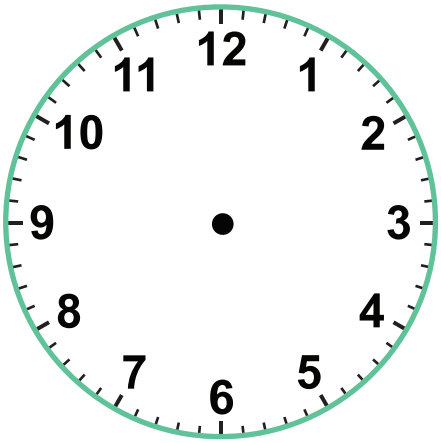

4:45

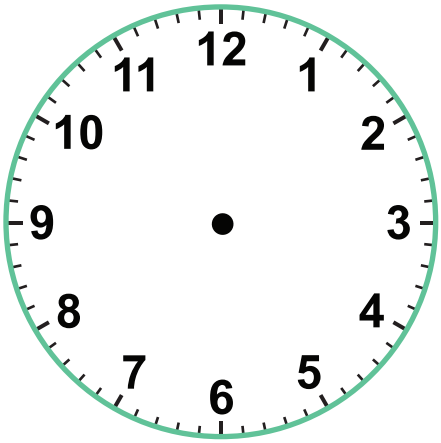

6:20

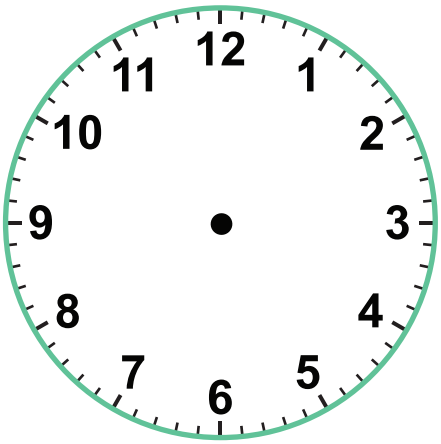

9:05

© ThuVienTiengAnh.Com