Name _____ Date _____

Clock Work #1

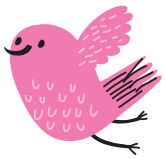

Write in the times shown on each clock below.

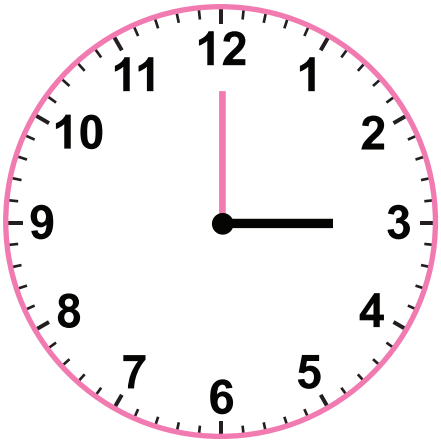

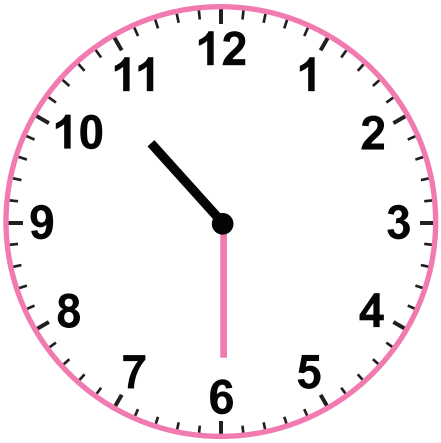

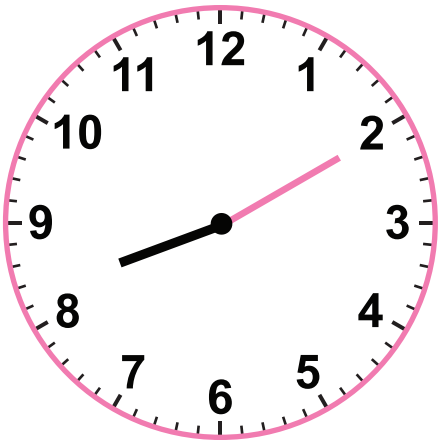

_____ _____ _____

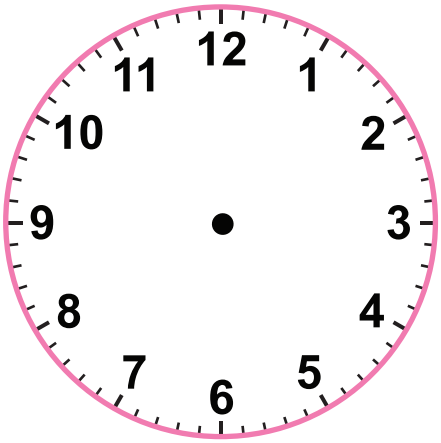

Draw the hands on each clock to show the times below.

12:00

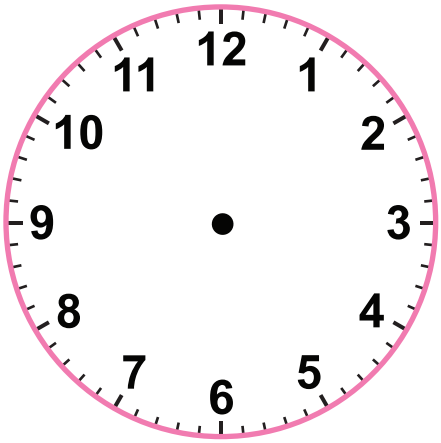

6:15

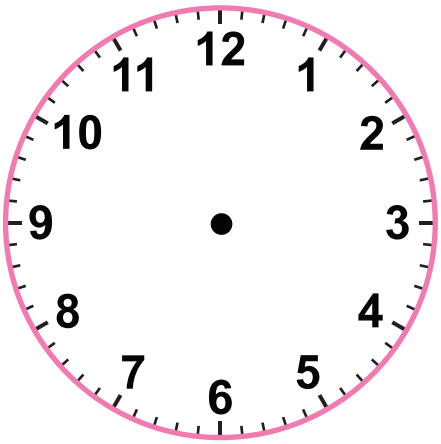

2:35

© ThuVienTiengAnh.Com