Christmas Math

Santa needs to know how many of each object is below. Add the objects together and write the answer in the box.

2 + 3 =

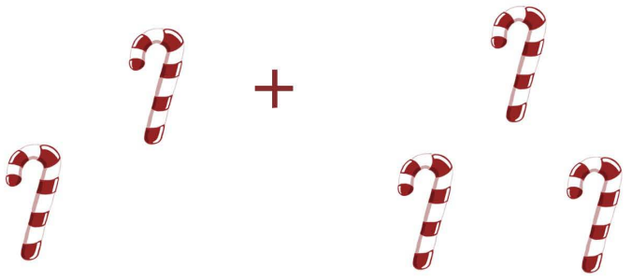

1 + 2 =

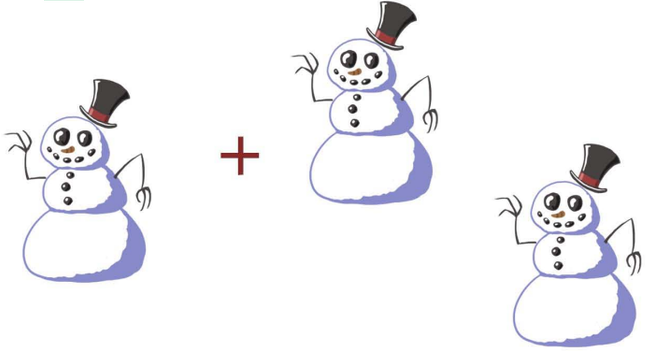

4 + 5 =

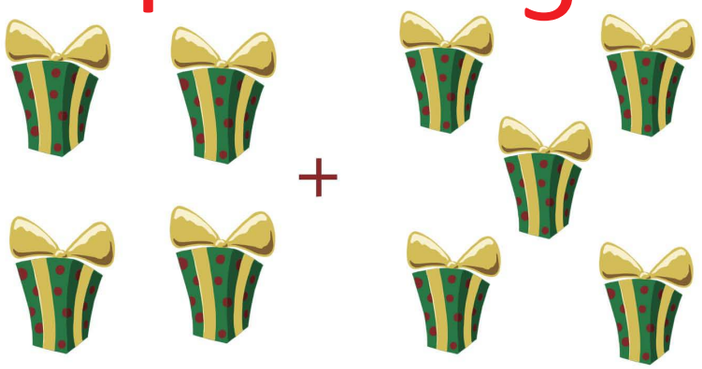

© ThuVienTiengAnh.Com