Name: _____ Date: _____

Characteristics of Trapezoids

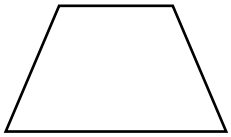

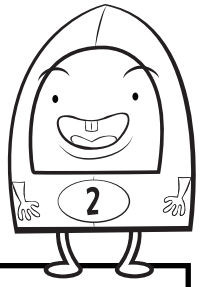

A **trapezoid** is a quadrilateral that has:

- Four sides
- Four corners
- At least one set of parallel lines

Part 1 - Is it a Trapezoid?

Directions: *Look at the shapes and decide whether or not each is a trapezoid. Then, explain how you know. Be sure to mention the characteristics!*

Shape	Is it a trapezoid?	Explanation
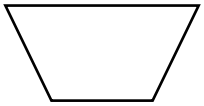		
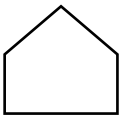		
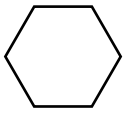		
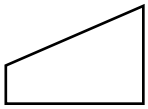		

Part 2 - Compare Shapes

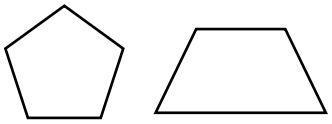

Directions: *Compare the shapes and answer the questions that follow.*

What do the two shapes have in common? What is different about the two shapes?

_____

_____

_____

_____

© ThuVienTiengAnh.Com