Name: _____ Date: _____

Characteristics of Pentagons

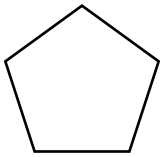

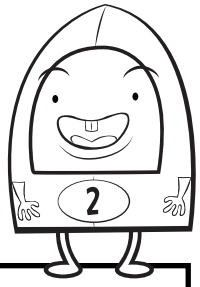

A **pentagon** is a polygon that has:

- Five sides
- Five angles

Part 1 - Is it a Pentagon?

Directions: *Look at the shapes and decide if each is a pentagon. Then explain your answer. Be sure to mention the shape's characteristics!*

Shape	Is it a pentagon?	Explanation
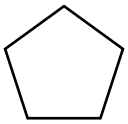		
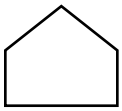		
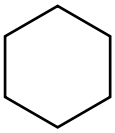		
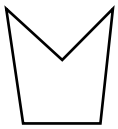		

Part 2 - Compare Shapes

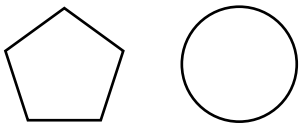

Directions: *Compare the shapes and answer the questions that follow.*

What do the two shapes have in common? What is different about the two shapes?

_____

_____

_____

_____

© ThuVienTiengAnh.Com