Name: _____ Date: _____

Characteristics of Cylinders

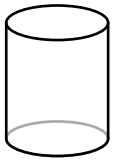

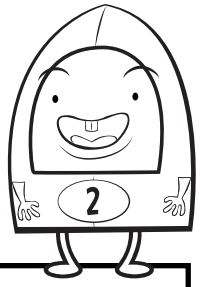

A **cylinder** is a round 3-dimensional shape that:

- has two circular bases
- has one curved side

Part 1 - Is it a Cylinder?

Directions: *Look at the shapes and decide whether or not each is a cylinder. Then explain how you know. Be sure to mention the characteristics!*

Shape	Is it a cylinder?	Explanation
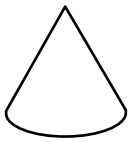		
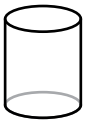		
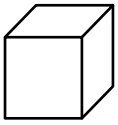		
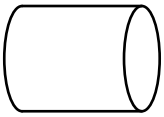		

Part 2 - Compare Shapes

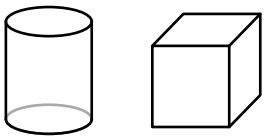

Directions: *Compare the shapes and answer the questions that follow.*

What do the two shapes have in common? What is different about the two shapes?

_____

_____

_____

_____

© ThuVienTiengAnh.Com