# Measure the Shoes

Use a **centimeter** ruler to measure the length of each shoe.
Can you find Mark's shoe? It is roughly 6 centimeters long. Circle Mark's shoe.

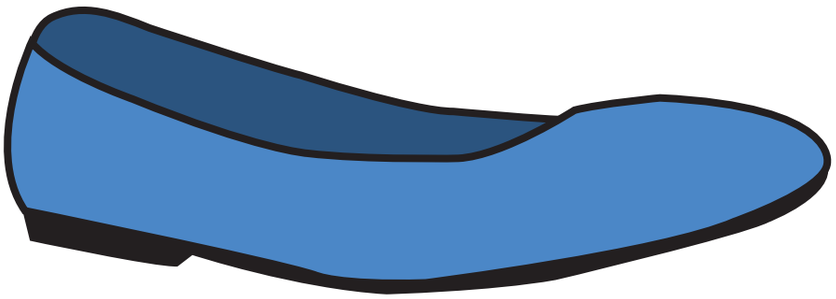

centimeters

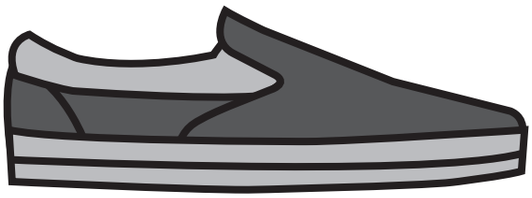

centimeters

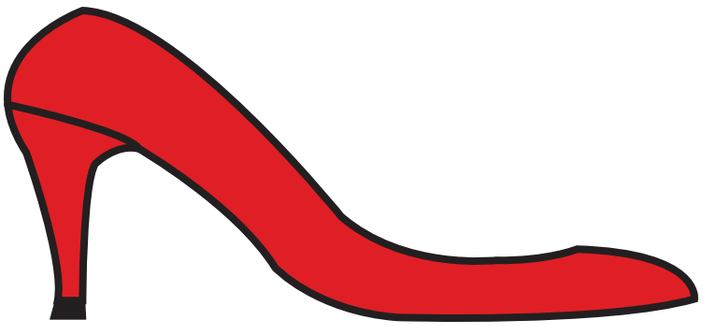

centimeters

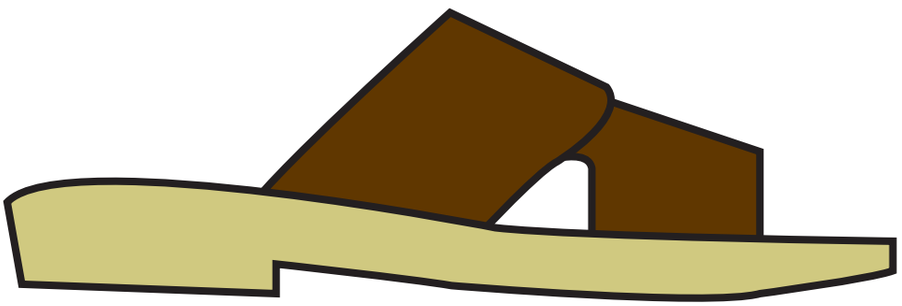

centimeters

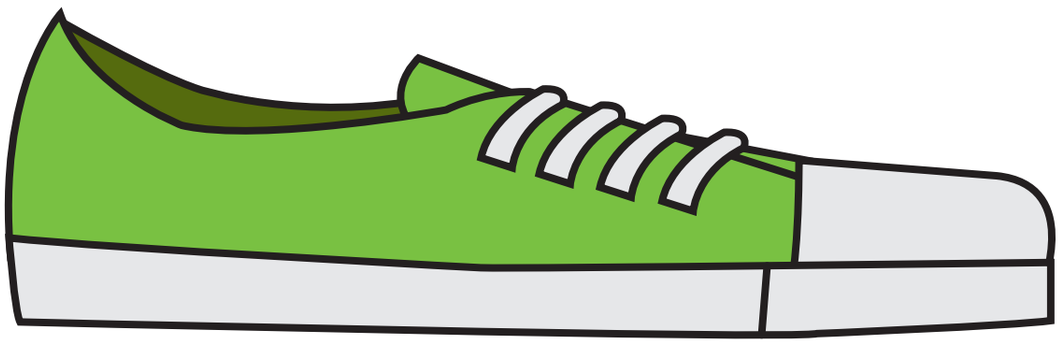

centimeters

© ThuVienTiengAnh.Com