Calculating Area at the Zoo

Name:_____ Date:_____

Find the area of each animal enclosure at the zoo. **Remember:** Area= Length x Width

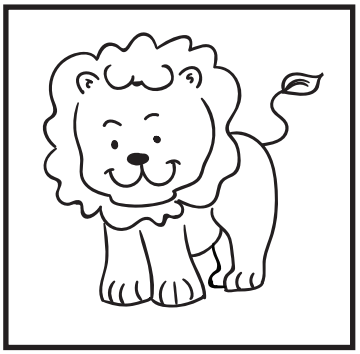

53 ft.

38 ft.

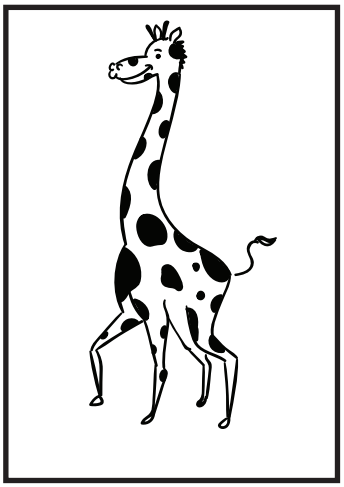

24 ft.

97 ft.

19 ft.

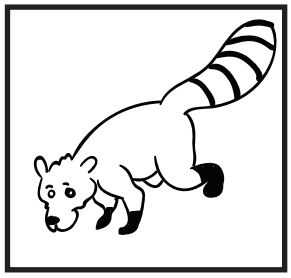

19 ft.

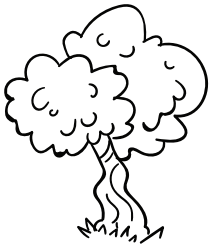

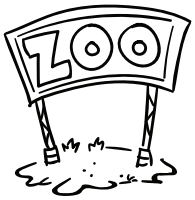

16 ft.

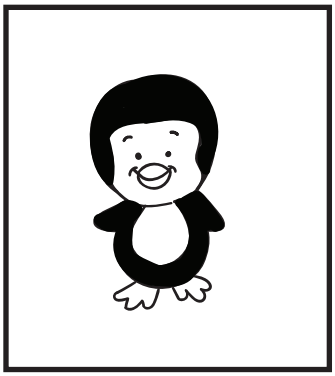

59 ft.

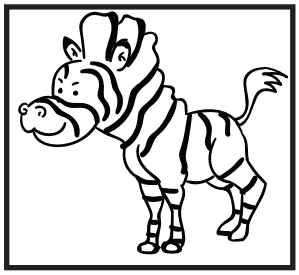

31 ft.

31 ft.

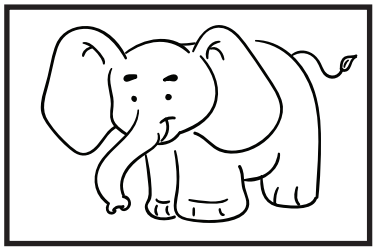

72 ft.

47 ft.

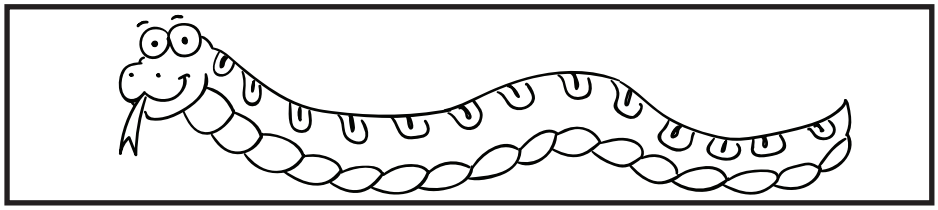

84 ft.

12ft.

25 ft.

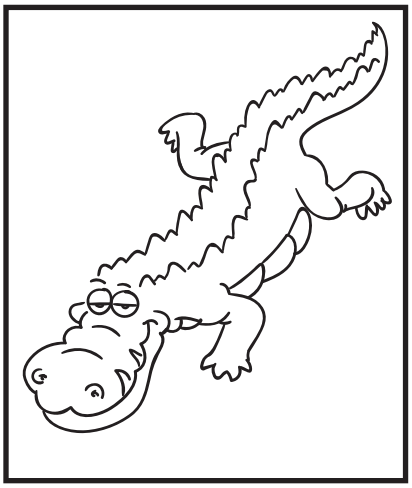

65 ft.

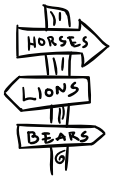

29 ft.

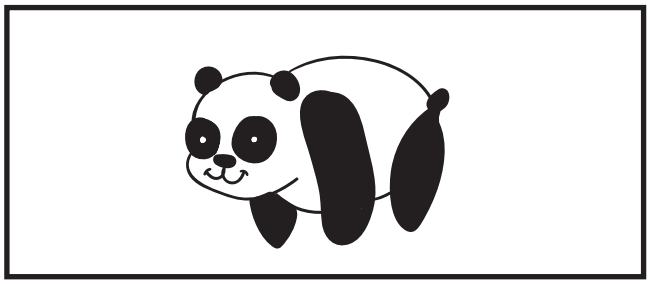

26 ft.

© ThuVienTiengAnh.Com