Calculating Elapsed Time

For each problem below, read both clocks and calculate how much time has elapsed.
Write your response on the lines provided.

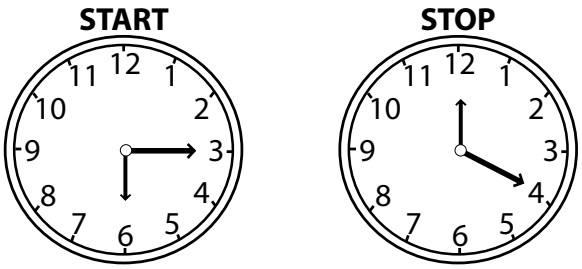

1. Elapsed Time: _____

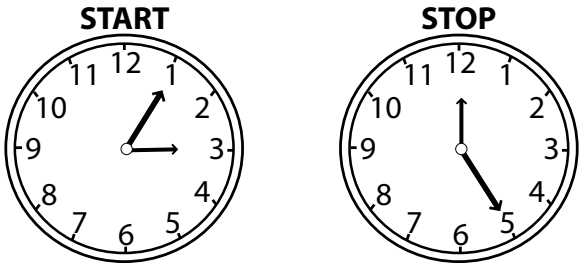

2. Elapsed Time: _____

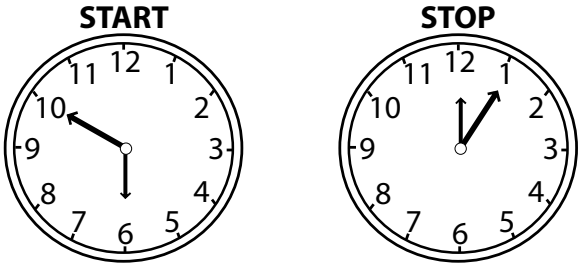

3. Elapsed Time: _____

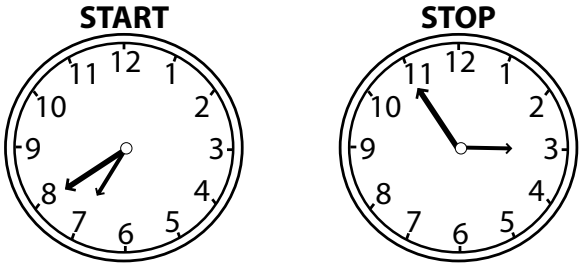

4. Elapsed Time: _____

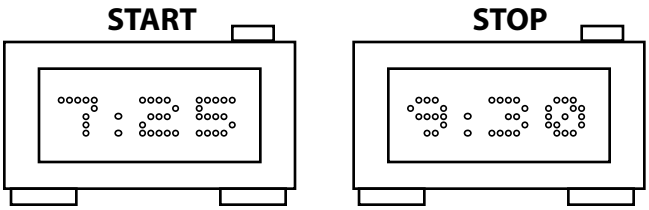

5. Elapsed Time: _____

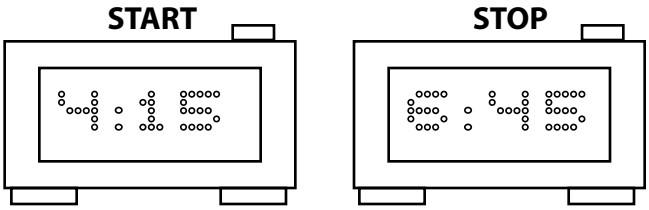

6. Elapsed Time: _____

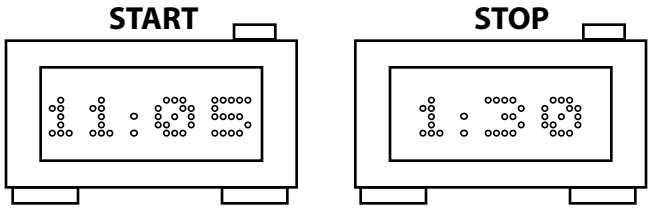

7. Elapsed Time: _____

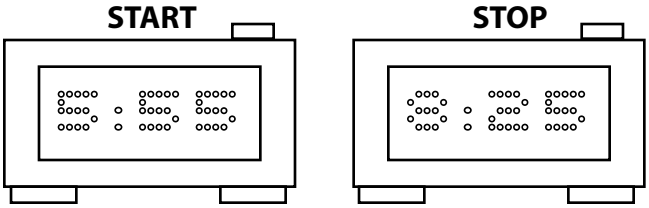

8. Elapsed Time: _____

© ThuVienTiengAnh.Com