Math Addition

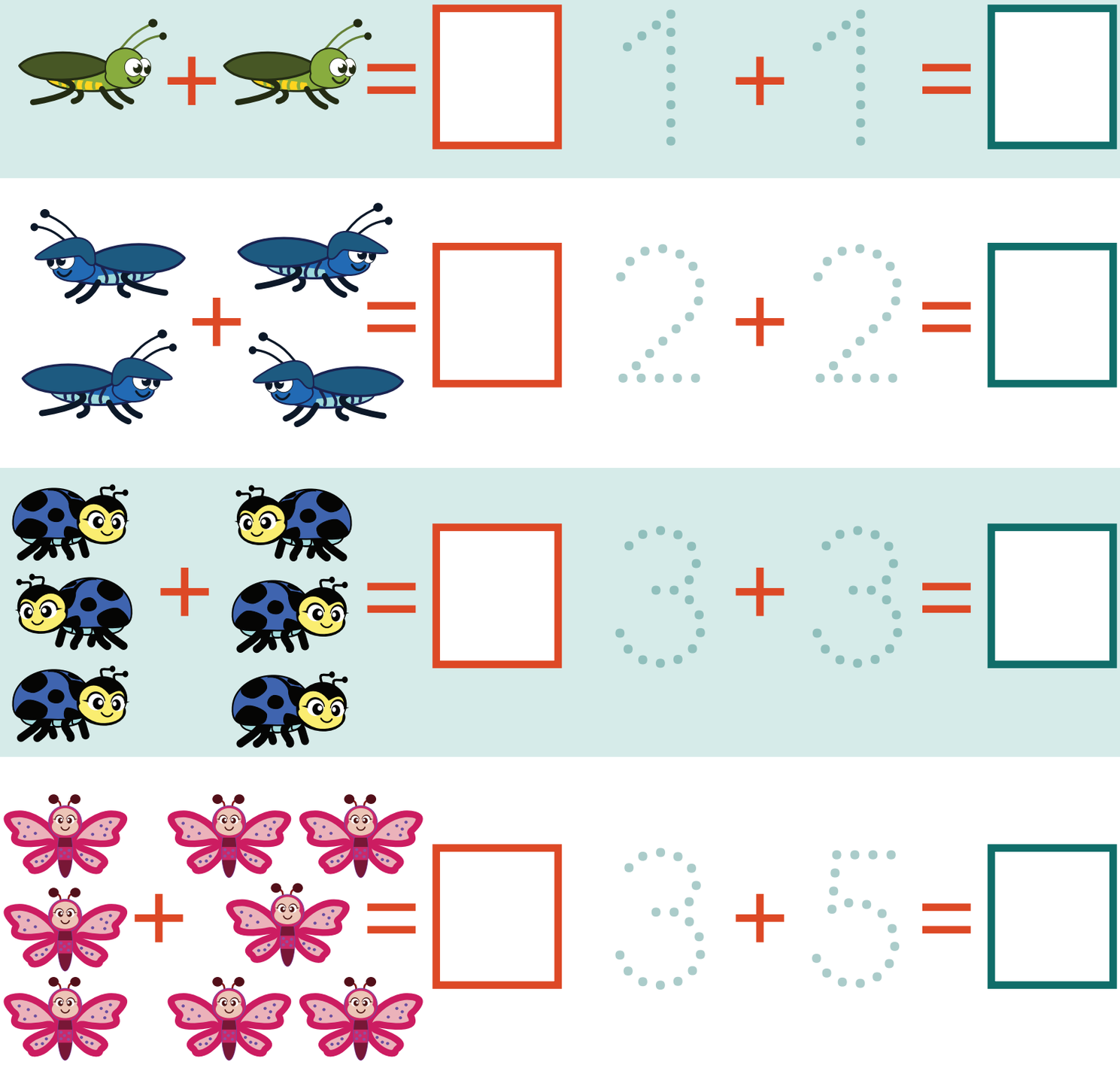

Count up the critters to complete each addition problem. Then trace the numbers and write your answers in the empty box.

© ThuVienTiengAnh.Com