Math Addition

Count up the critters to complete each addition problem. Then trace the numbers and write your answers in the empty box.

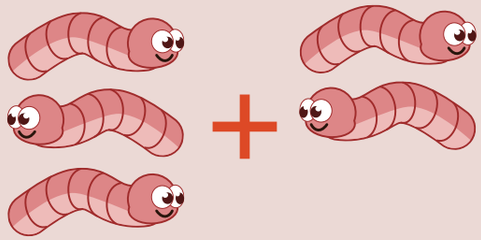

+ = □ 3 + 2 = □

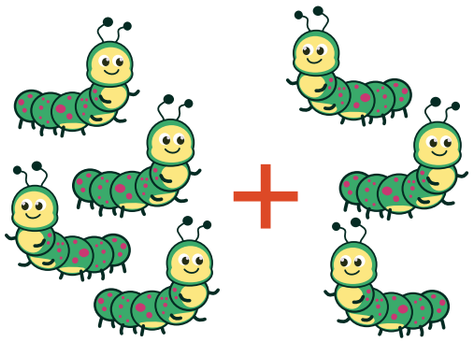

+ = □ 4 + 5 = □

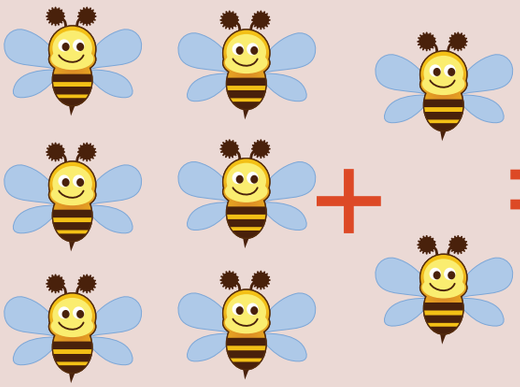

+ = □ 6 + 2 = □

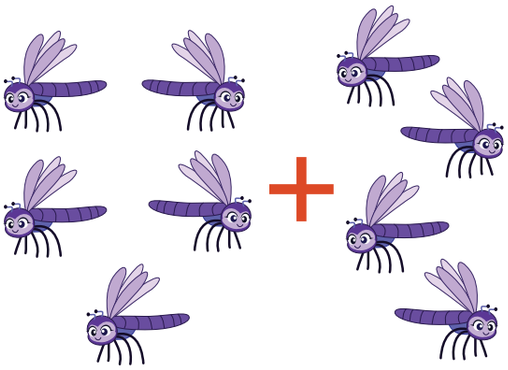

+ = □ 5 + 4 = □

© ThuVienTiengAnh.Com