Bird Addition

Add together the birds that are in each box and write your answer in the box to the right.

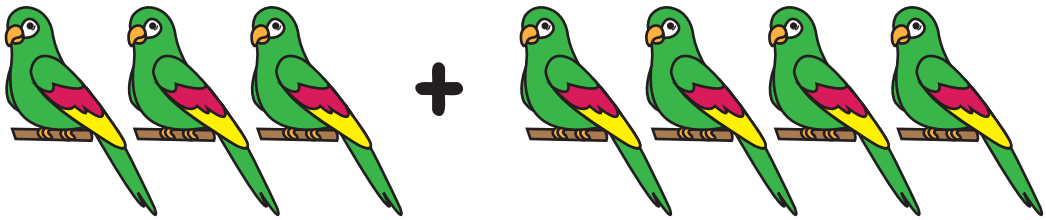	3+4= _____
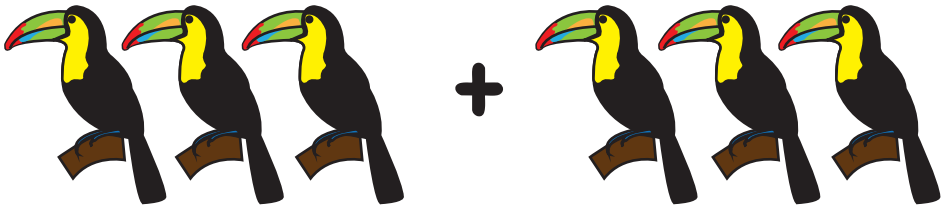	3+3= _____
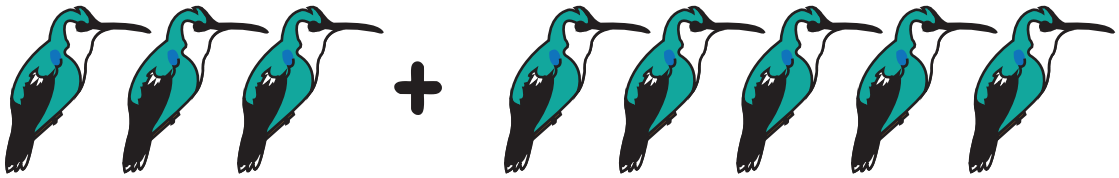	3+5= _____
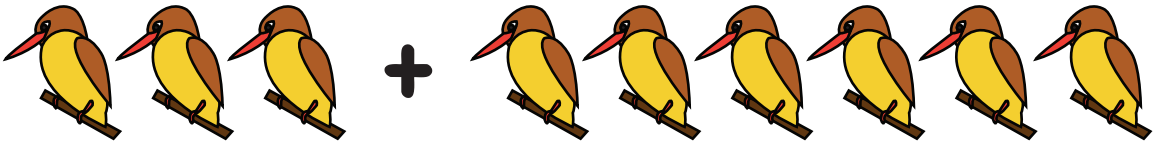	3+6= _____

© ThuVienTiengAnh.Com