Basketball - What is Multiplication?

A basketball player can score either a 2 point shot or a 3 point shot. You will be figuring out how many points some of the players on the team score by filling in the chart.

Example:

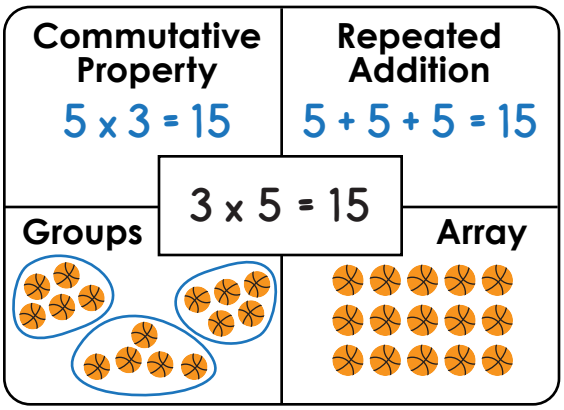

Francisco shot 5 baskets. Each was worth 3 points. How many points did he score?

1.

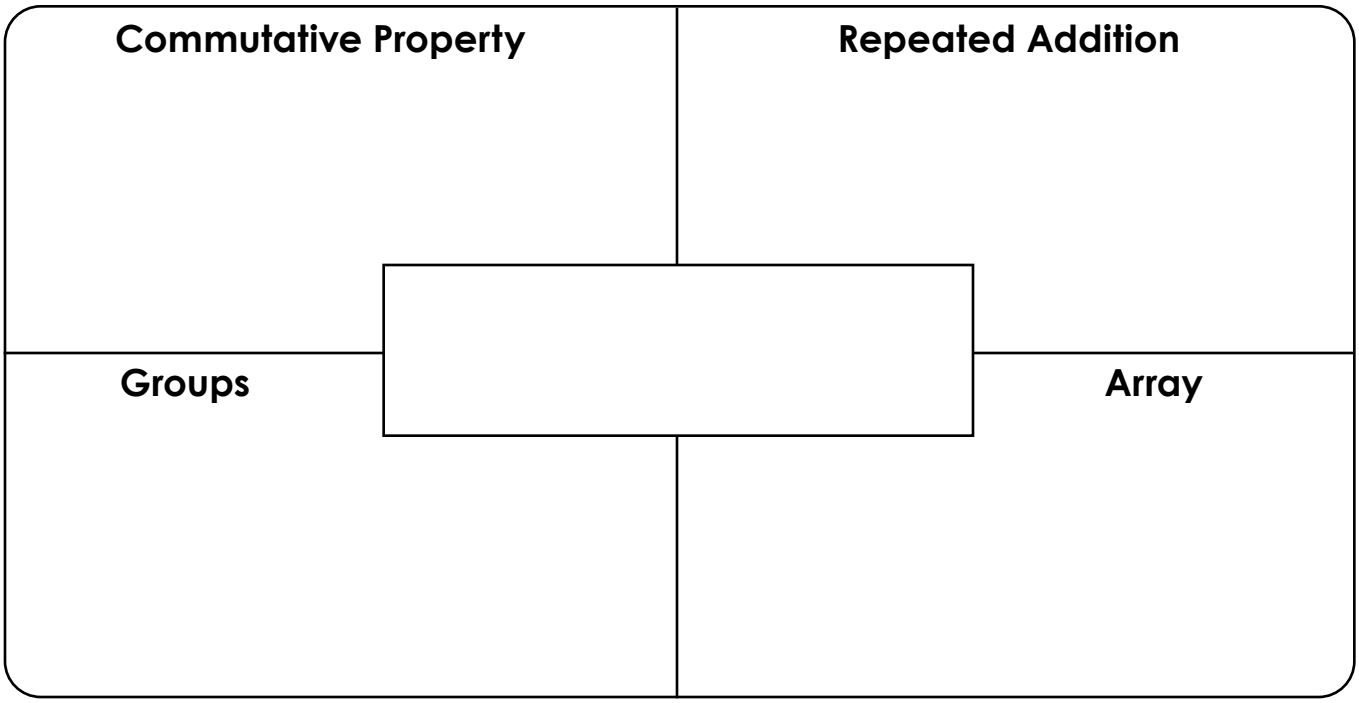

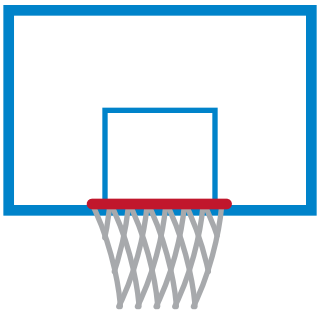

Heather shot 6 baskets. Each was worth 2 points. How many points did she score? Fill in the chart.

© ThuVienTiengAnh.Com

Basketball - What is Multiplication?

2. Gerald shot 7 baskets. Each was worth 3 points. How many points did he score? Fill in the chart.

Commutative Property	Repeated Addition
Groups	**Array**

3. Cara shot 8 baskets. Each was worth 2 points. How many points did she score? Fill in the chart.

Commutative Property	Repeated Addition
Groups	**Array**

© ThuVienTiengAnh.Com