Name: _____ Date: _____

Balance Each Side

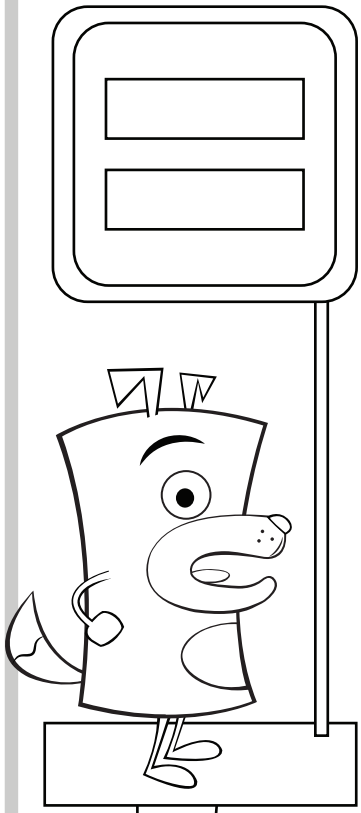

Fill in the missing numbers to make the equations correct.

5 + _ = 4 + 4

6 + 5 = _ + 6

10 - 3 = 4 + _

9 - 7 = _ - 8

_ + 4 = 9 + 1

5 + 4 = _ + 7

12 - _ = 6 + 2

2 + 8 = 14 - _

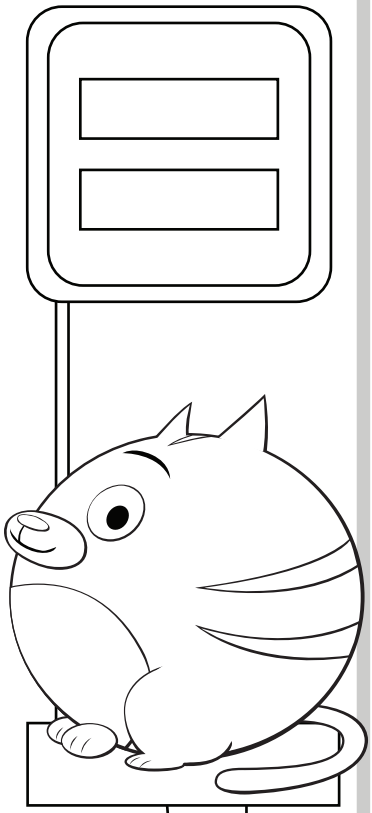

© ThuVienTiengAnh.Com