Name: _____ Date: _____

Describe the Array

Hint:

Row

Remember that a row is a horizontal line of objects

1.

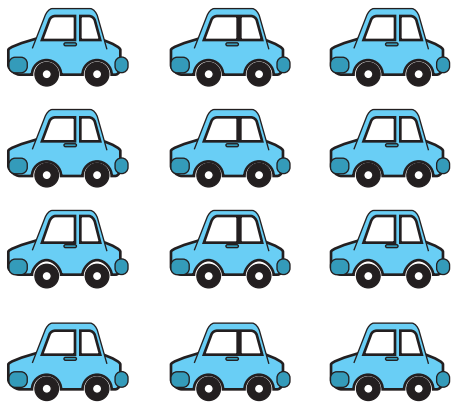

How many rows of cars are there? _____

How many cars are in each row? _____

2.

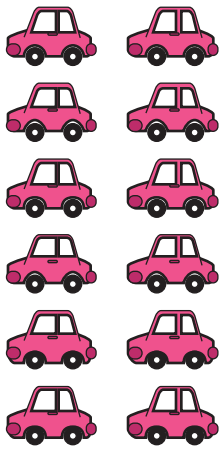

How many rows of cars are there? _____

How many cars are in each row? _____

3.

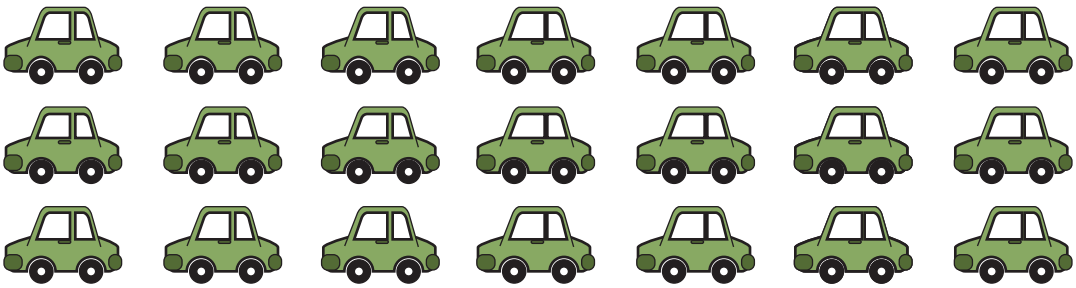

How many rows of cars are there? _____

How many cars are in each row? _____

© ThuVienTiengAnh.Com

4.

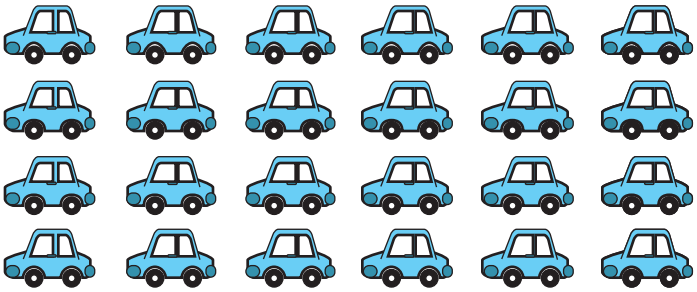

How many rows of cars are there? _____

How many cars are in each row? _____

5.

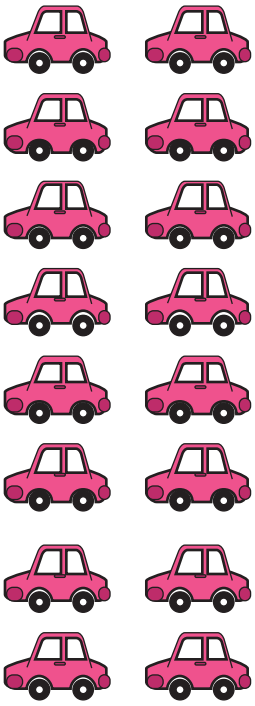

How many rows of cars are there? _____

How many cars are in each row? _____

6.

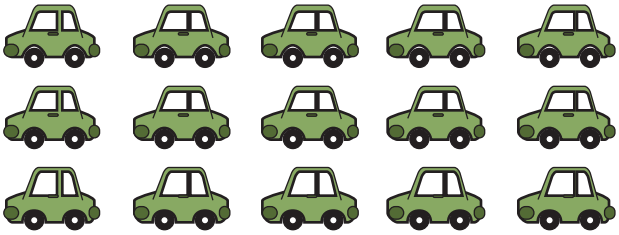

How many rows of cars are there? _____

How many cars are in each row? _____

© ThuVienTiengAnh.Com