Which Alien is taller?

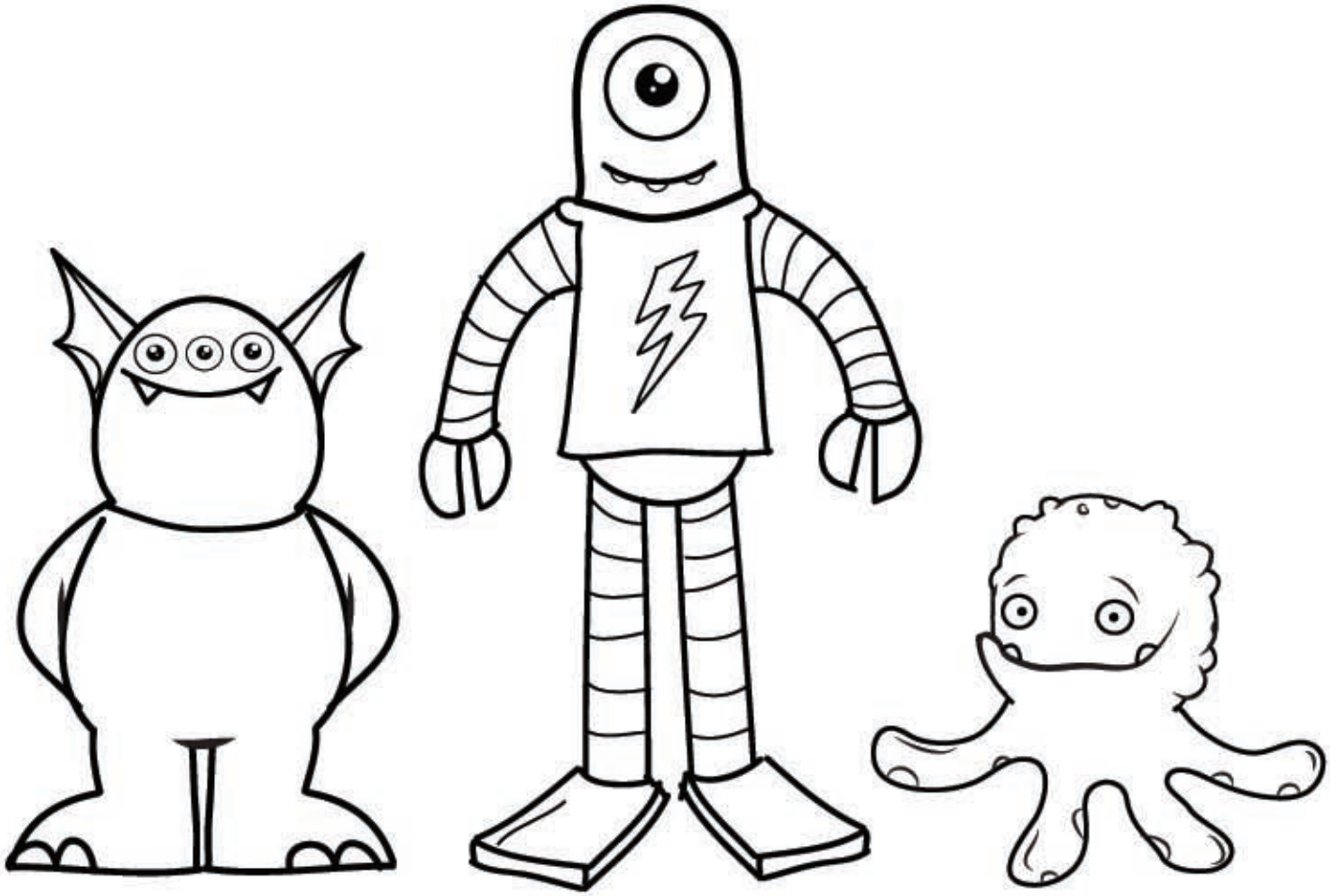

Number each Space Alien from tallest to shortest.

A. _____ B. _____ C. _____

© ThuVienTiengAnh.Com