NUMBER LINE ADDITION 4

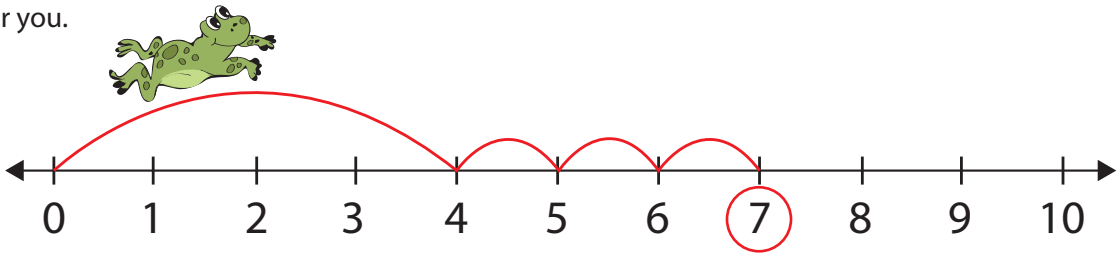

Solve the following problems using the number line. Show each problem on the number line, then write the answer. The first one is done for you.

Parent tip: First ask your child to make one big jump from 0 to 4. Then ask him to make tiny jumps to move 3 spaces ahead and circle the number he lands on.

1 + 3 = ...

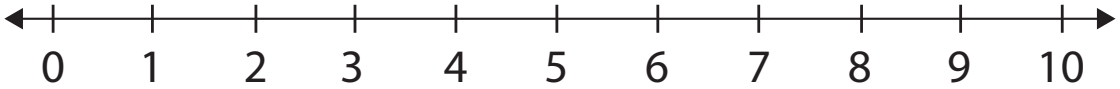

5 + 3 = ...

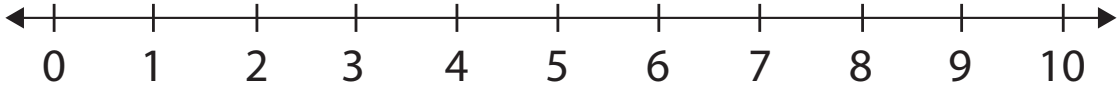

8 +1= .....

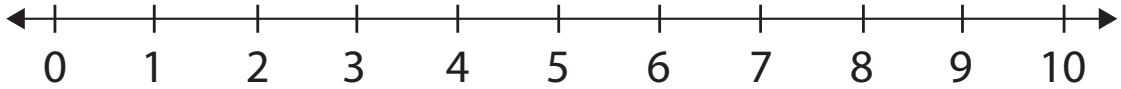

2 + 6 = ...

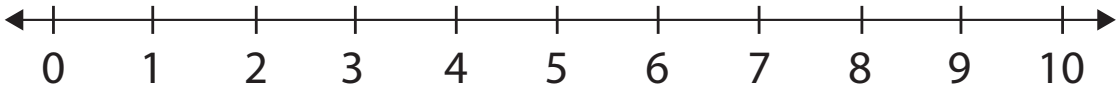

4 + 5 = ...

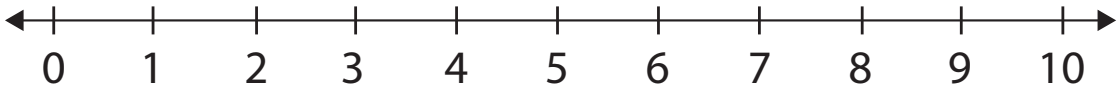

© ThuVienTiengAnh.Com