Name _____ Date _____

SPORTS MATH

How many of each picture do you see?
Add them up and write the number in the box!

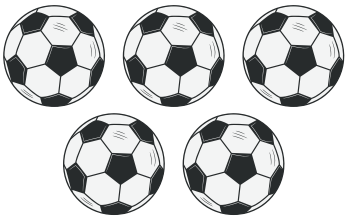

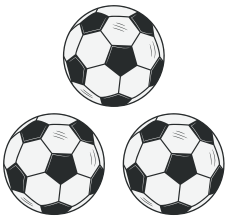

5 + 3 = ☐

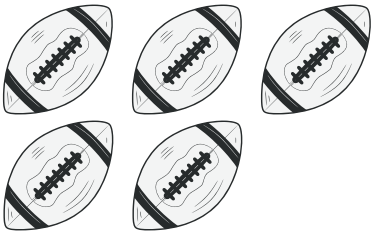

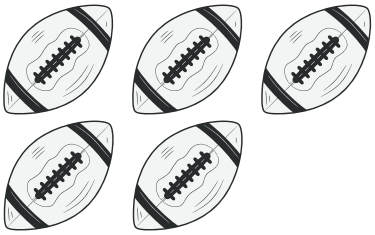

5 + 5 = ☐

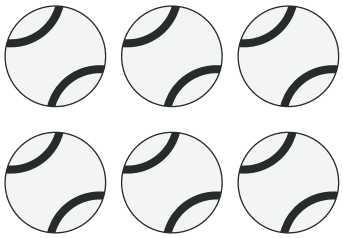

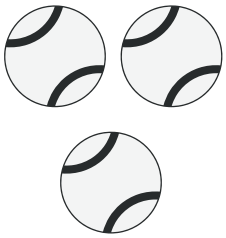

6 + 3 = ☐

© ThuVienTiengAnh.Com