medium

Space Math

How many of each picture do you see? Add them up and write the number in the box!

9

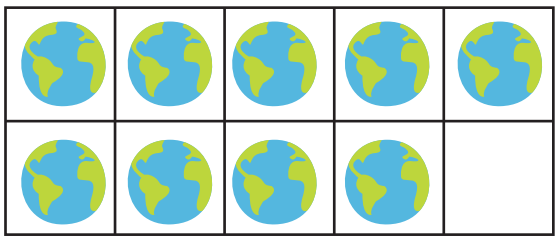

+

7

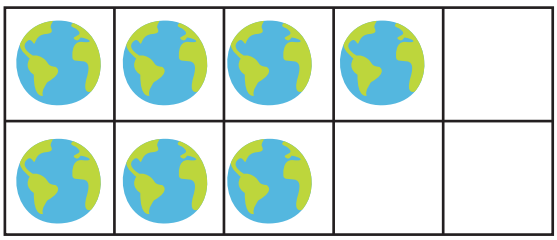

=

10

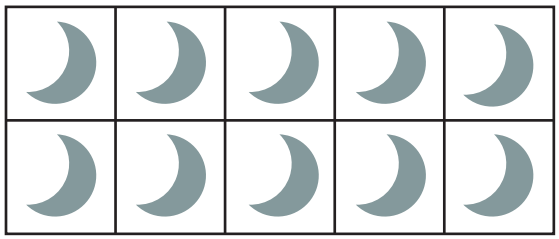

+

5

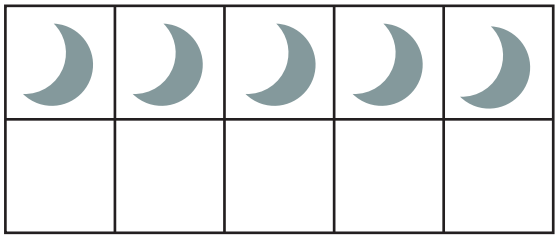

=

7

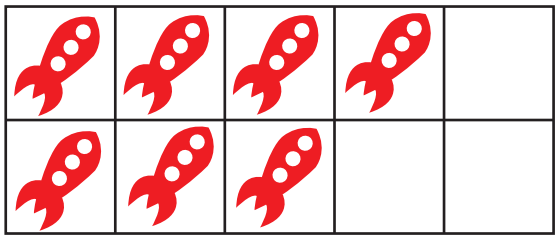

+

8

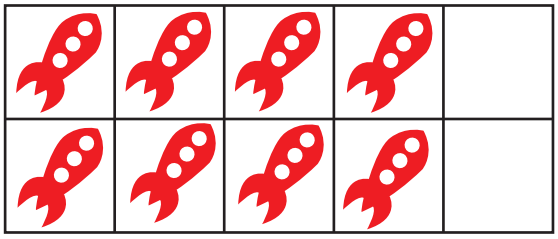

=

© ThuVienTiengAnh.Com