medium

Shape Math

How many of each picture do you see? Add them up and write the number in the box!

10 + 10 = ☐

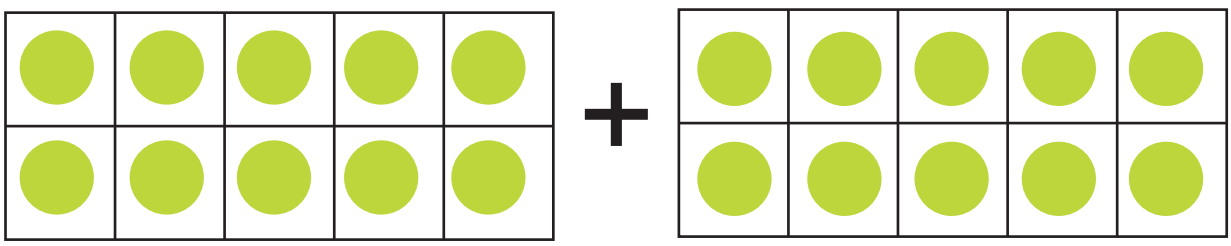

10 + 9 = ☐

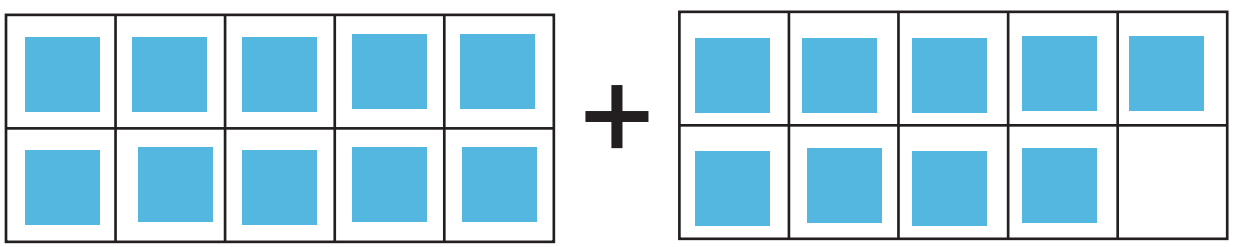

9 + 9 = ☐

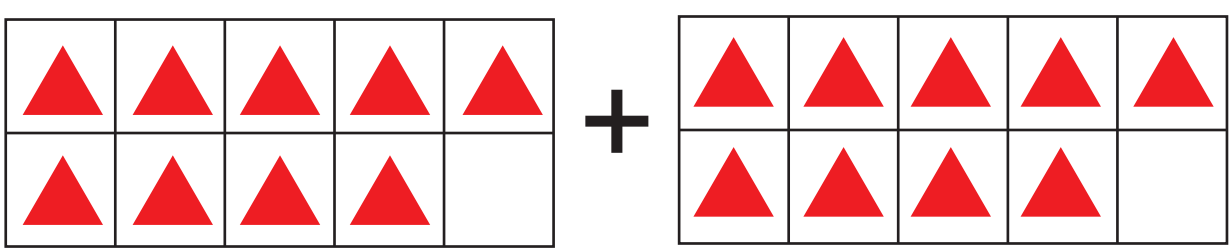

© ThuVienTiengAnh.Com