In Space

Read each problem. Use the picture graph to help you answer the questions.

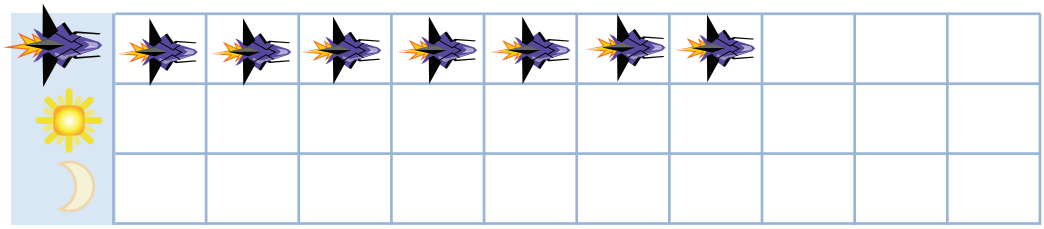

There are 7 spaceships, 3 suns and 1 moon. How many items are there all together?

_____things

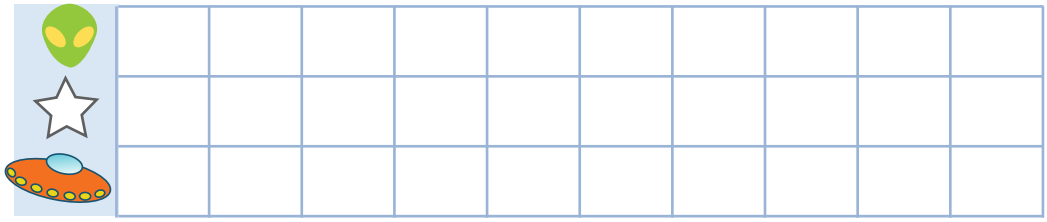

Astronaut Beatriz found 2 aliens, 5 stars and 6 UFOs. How many things did she find all together?

_____things

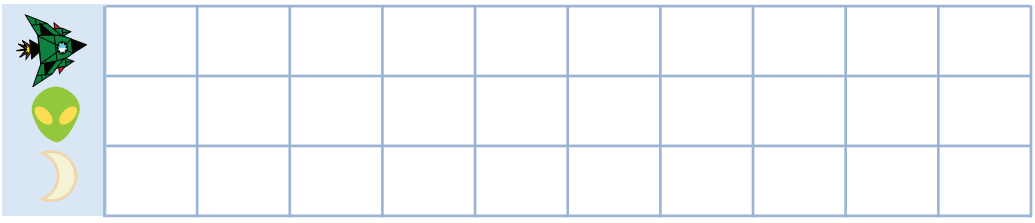

There are 3 spaceships, 4 aliens and 1 moon. How many things are there all together?

_____things

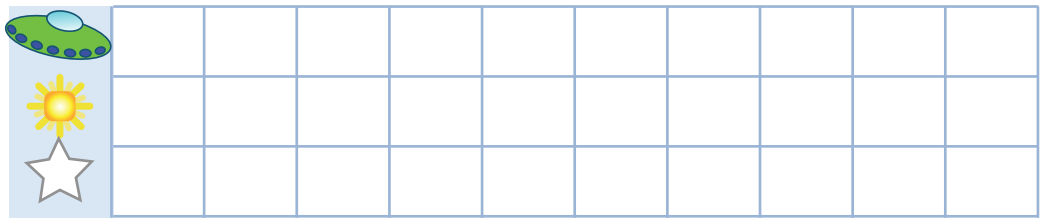

Astronaut Tommy saw 1 UFO, 7 suns and 6 stars. How many things did he see in all?

_____things

© ThuVienTiengAnh.Com