easy

Garden Math

How many of each picture do you see? Add them up and write the number in the box!

4 + 4 =

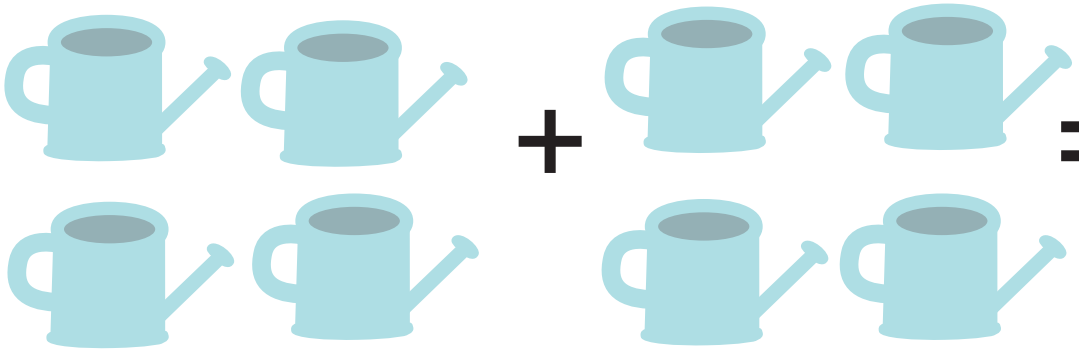

5 + 1 =

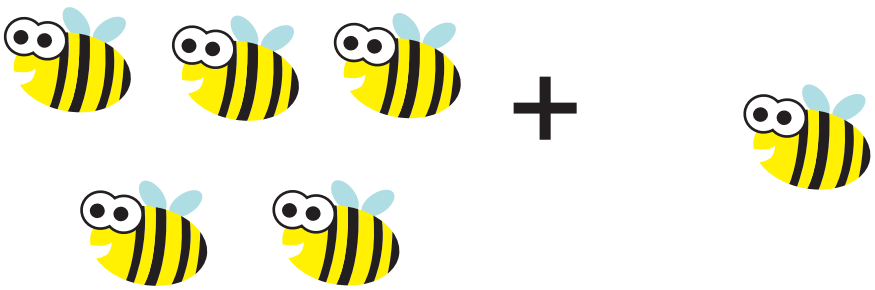

2 + 5 =

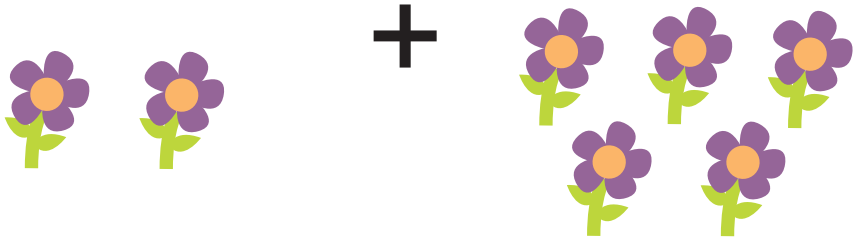

© ThuVienTiengAnh.Com