medium

Fruit Math

How many of each picture do you see? Add them up and write the number in the box!

10

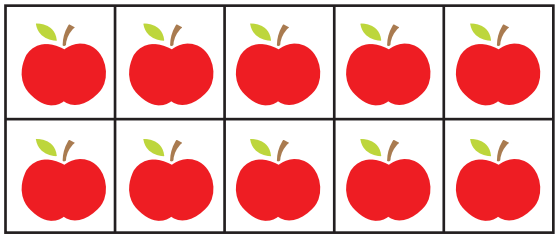

+

2

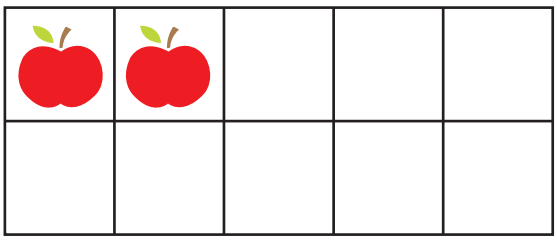

=

8

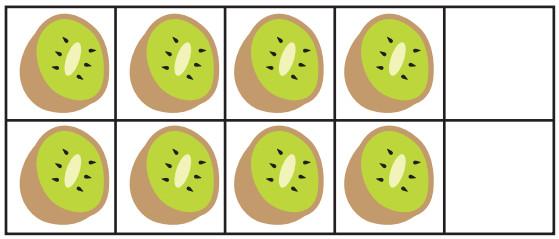

+

3

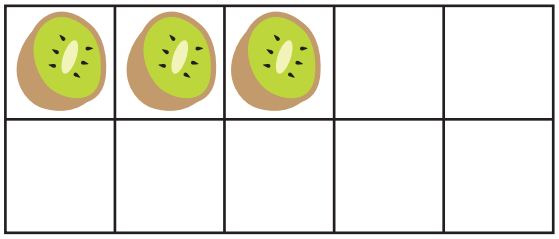

=

6

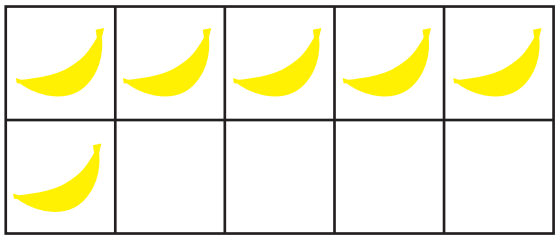

+

7

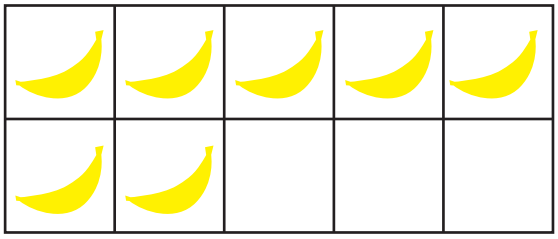

=

© ThuVienTiengAnh.Com