Math
Geometry

2-Dimensional Shapes

Draw or label each shape and write how many sides and corners it has in the table below.

Shape	Name	Number of Sides	Number of Corners
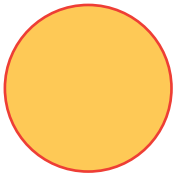	Circle	0	0
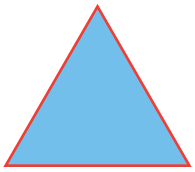			
	Square		
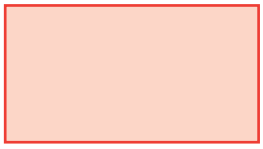			
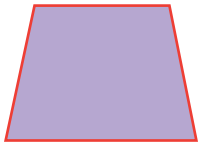			
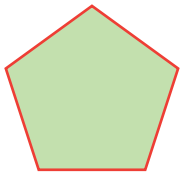			
	Hexagon		

© ThuVienTiengAnh.Com