Name _____ Date _____

Visually Subtracting Fractions

Model and solve the following expressions using the following steps:

1. Draw the minuend (the amount being subtracted from).
2. Subtract the subtrahend from the minuend (the amount being subtracted).
3. Complete the difference sentence stem.

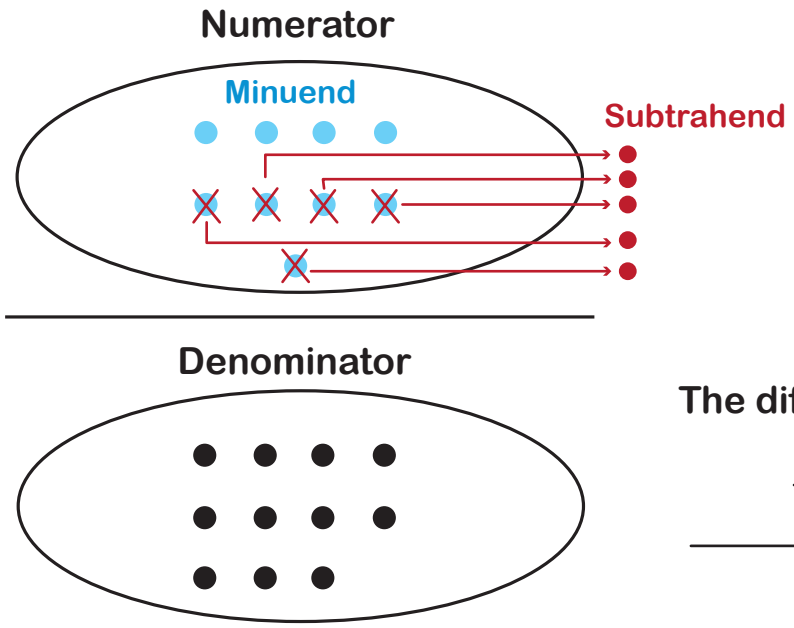

$\frac{9}{11} - \frac{5}{11}$

The difference is $\frac{4}{11}$.

1)

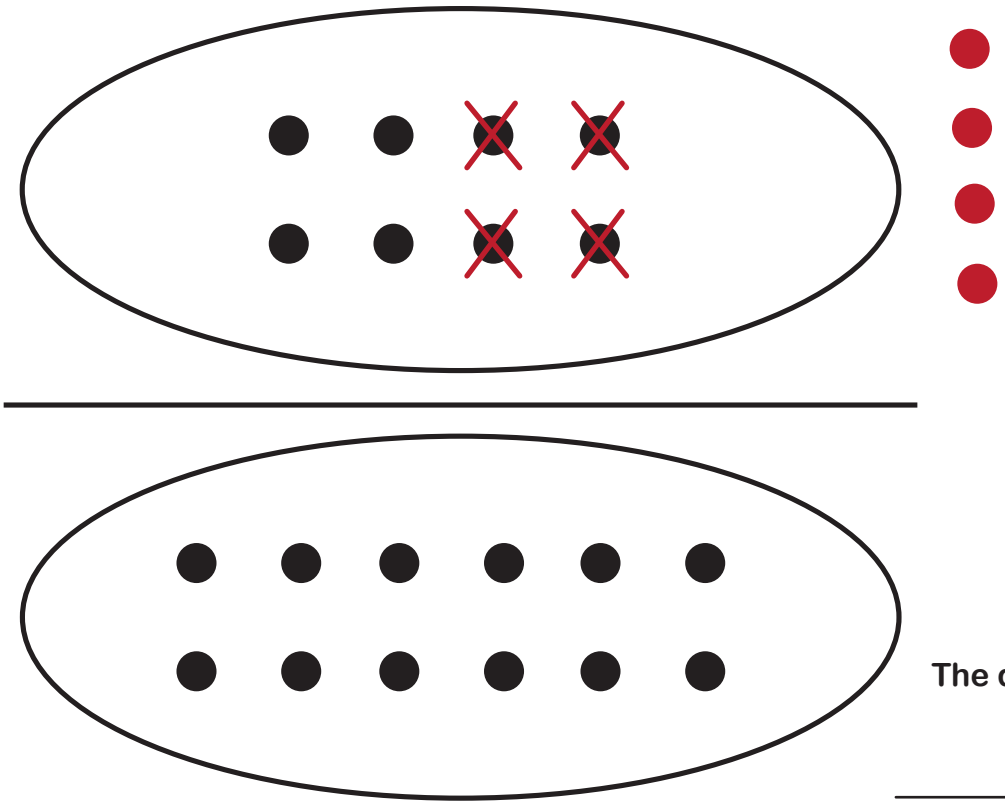

$\frac{8}{12} - \frac{4}{12}$

The difference is $\frac{4}{12}$.

© ThuVienTiengAnh.Com

Name _____ Date _____

Visually Subtracting Fractions

2)

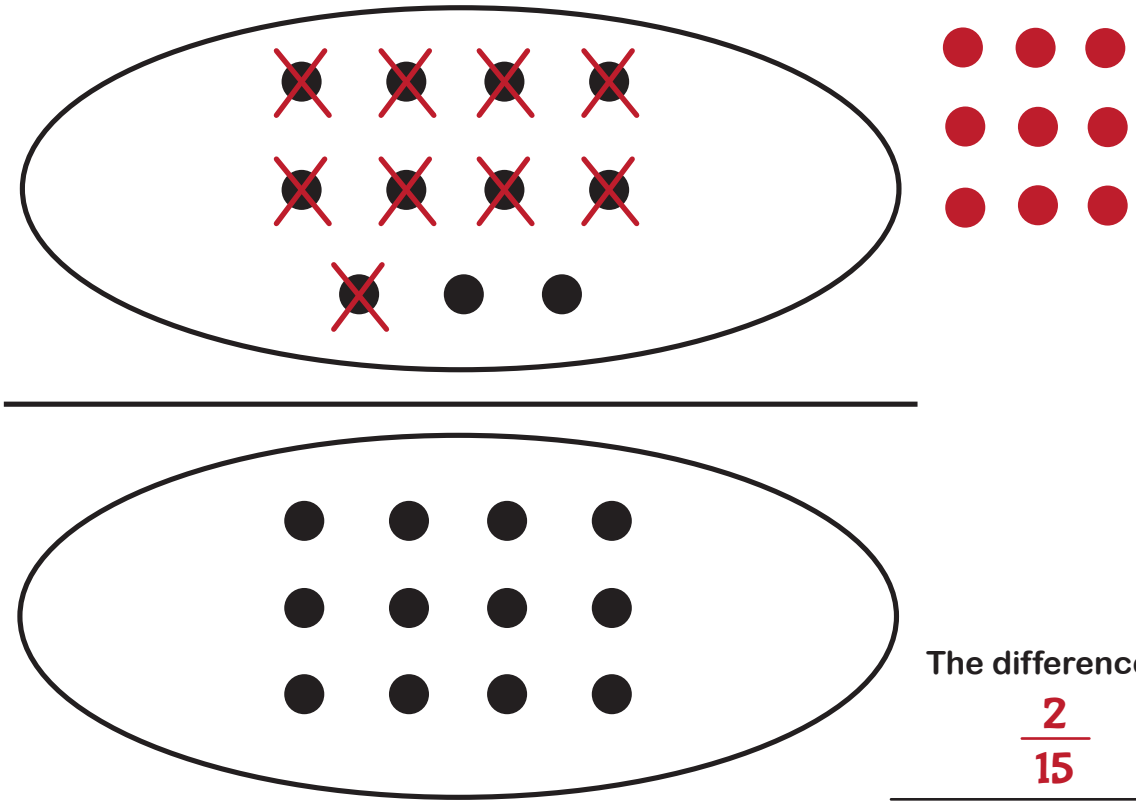

$\frac{11}{15} - \frac{9}{15}$

The difference is $\frac{2}{15}$.

3)

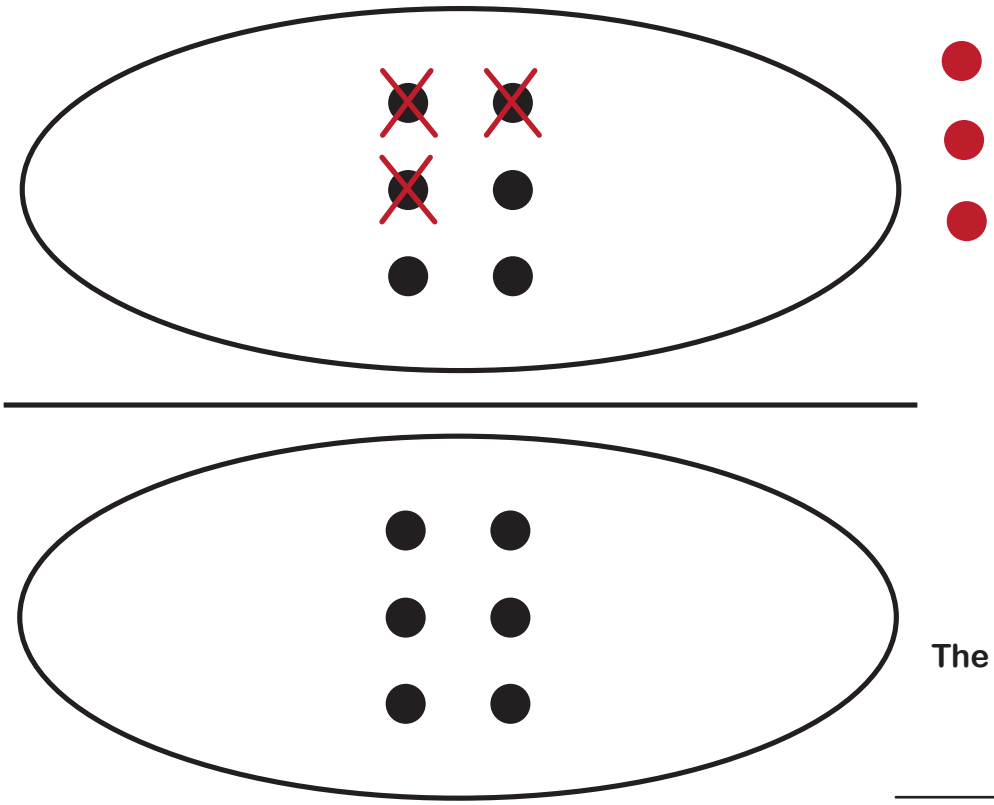

$\frac{6}{6} - \frac{3}{6}$

The difference is $\frac{3}{6}$.

© ThuVienTiengAnh.Com