Name:_____ Date:_____

Telling Time with AM & PM Check-in

Look at each clock carefully and write the time below.
Then use the sun or moon to decide if the time is am or pm. The first one is done for you.

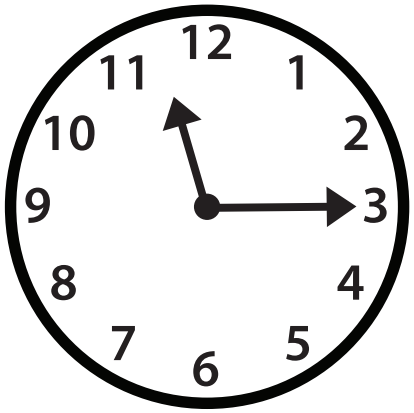

11 : 15 am / pm

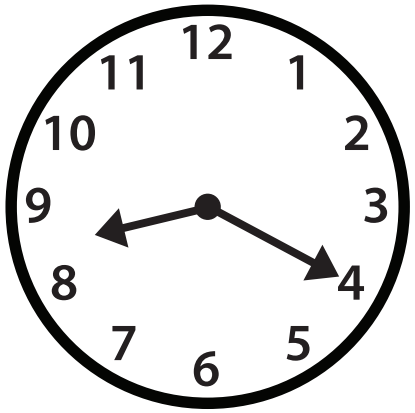

8 : 20 am / pm

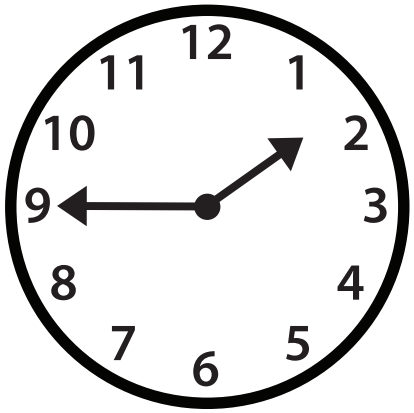

1 : 45 am / pm

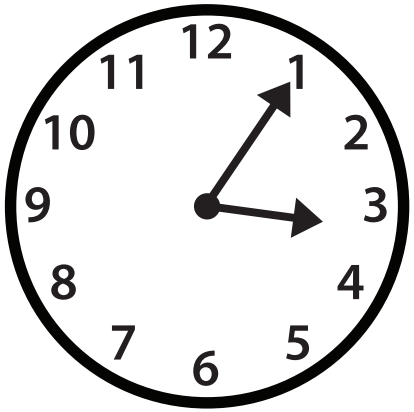

3 : 05 am / pm

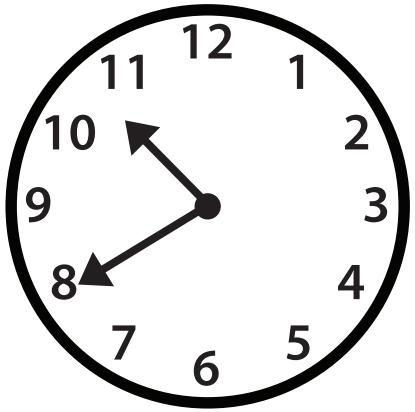

10 : 40 am / pm

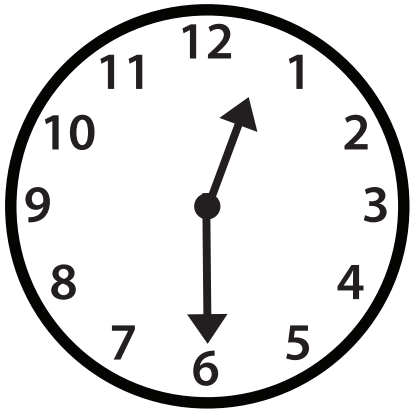

12 : 30 am / pm

© ThuVienTiengAnh.Com

Name:_____ Date:_____

Telling Time with AM & PM Check-in

Look at each clock carefully and write the time below.
Then use the sun or moon to decide if the time is am or pm. The first one is done for you.

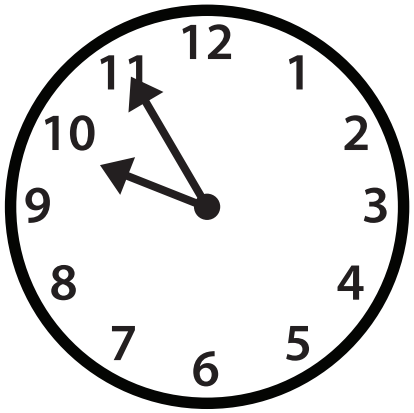

9 : 55 **am** / pm

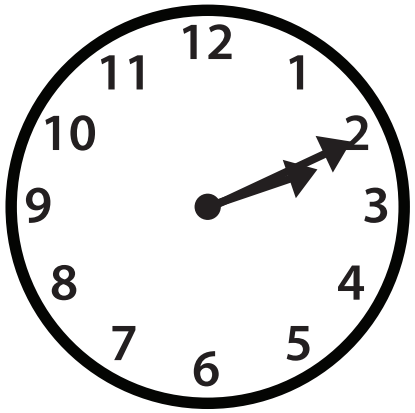

2 : 10 **am** / pm

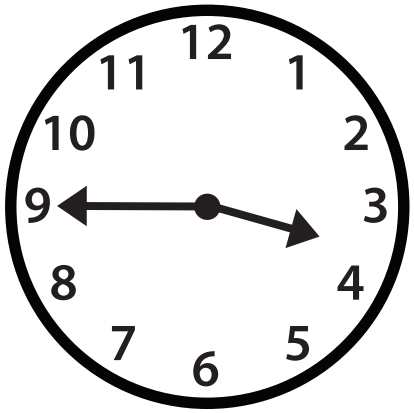

3 : 45 am / **pm**

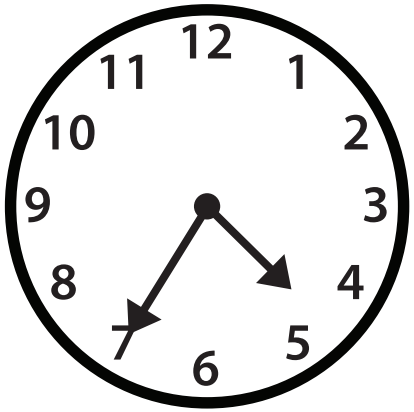

4 : 35 am / **pm**

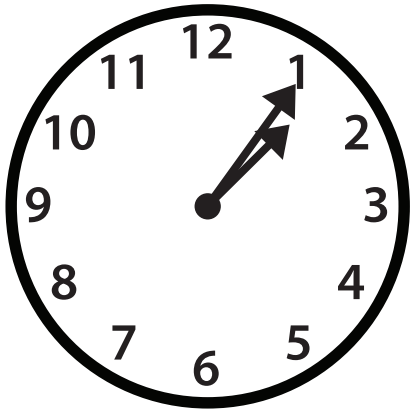

1 : 05 **am** / pm

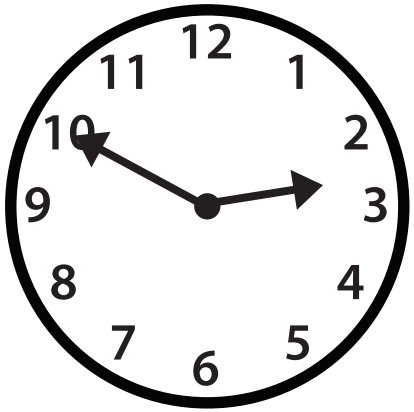

2 : 50 am / **pm**

© ThuVienTiengAnh.Com