Answers

Telling Time 2

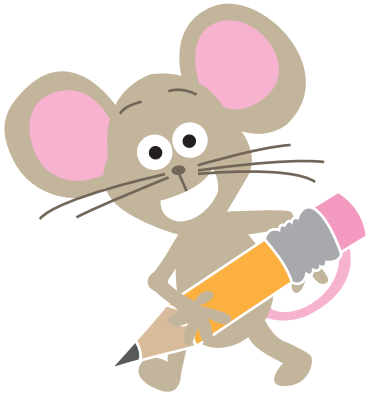

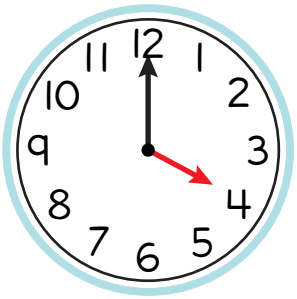

Melissa Mouse is learning how to read a clock. Help her finish writing the times for each clock by looking at each clock and writing the time you see.

4 :00

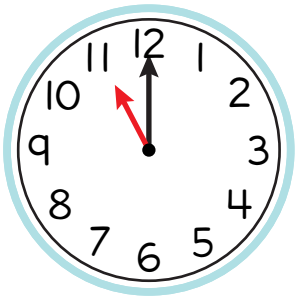

11 :00

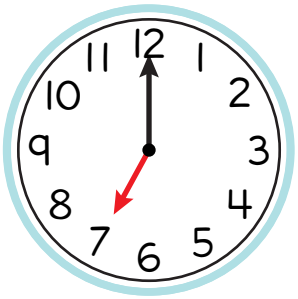

7 :00

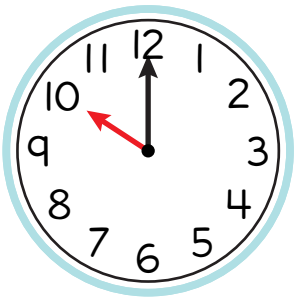

10 :00

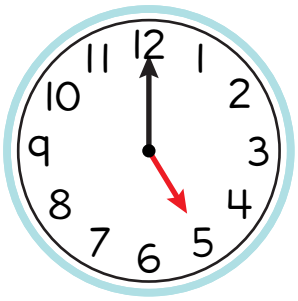

5 :00

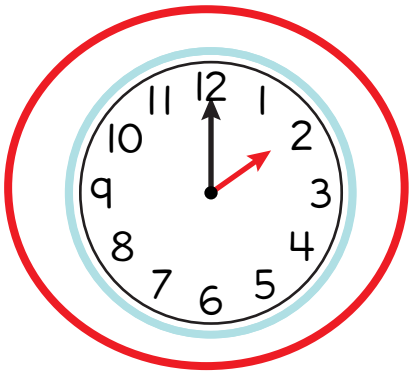

2 :00

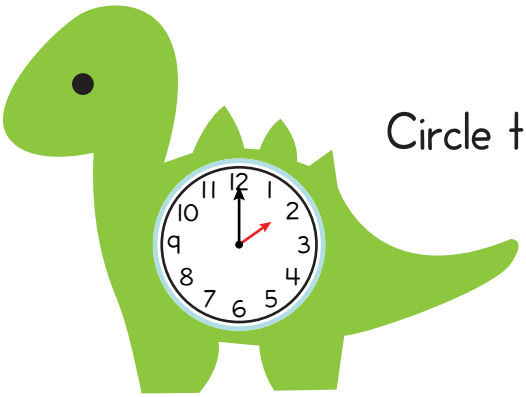

Circle the clock that shows **2:00**. Copy the hands onto Melissa's new dinosaur clock.

© ThuVienTiengAnh.Com