Name ANSWERS Date

Tape Diagram Displays

Directions: Cut the cards and review the fractional amount each card represents.

Card A

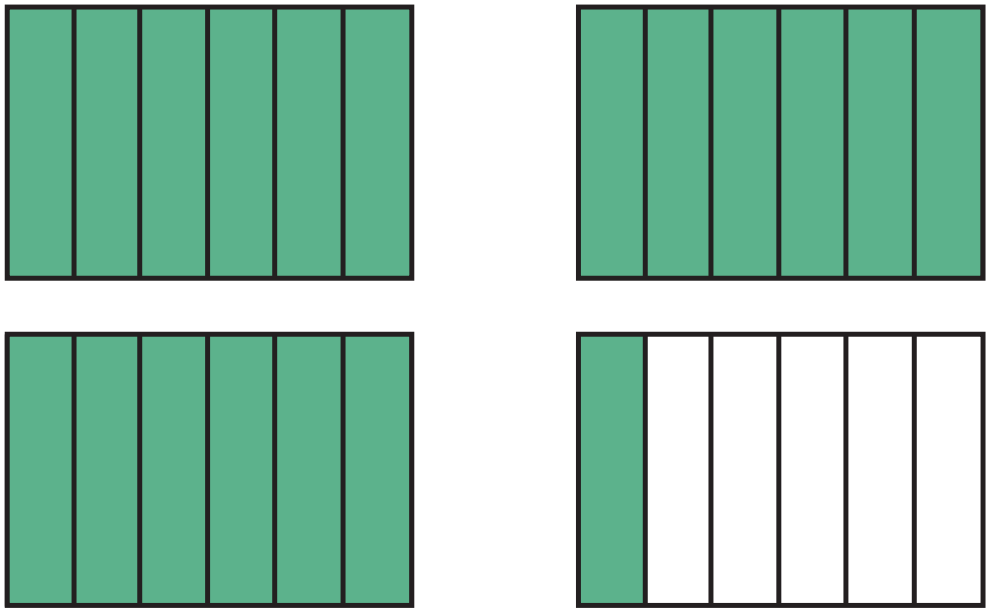

$3\frac{1}{6}$ or $\frac{19}{6}$

Card B

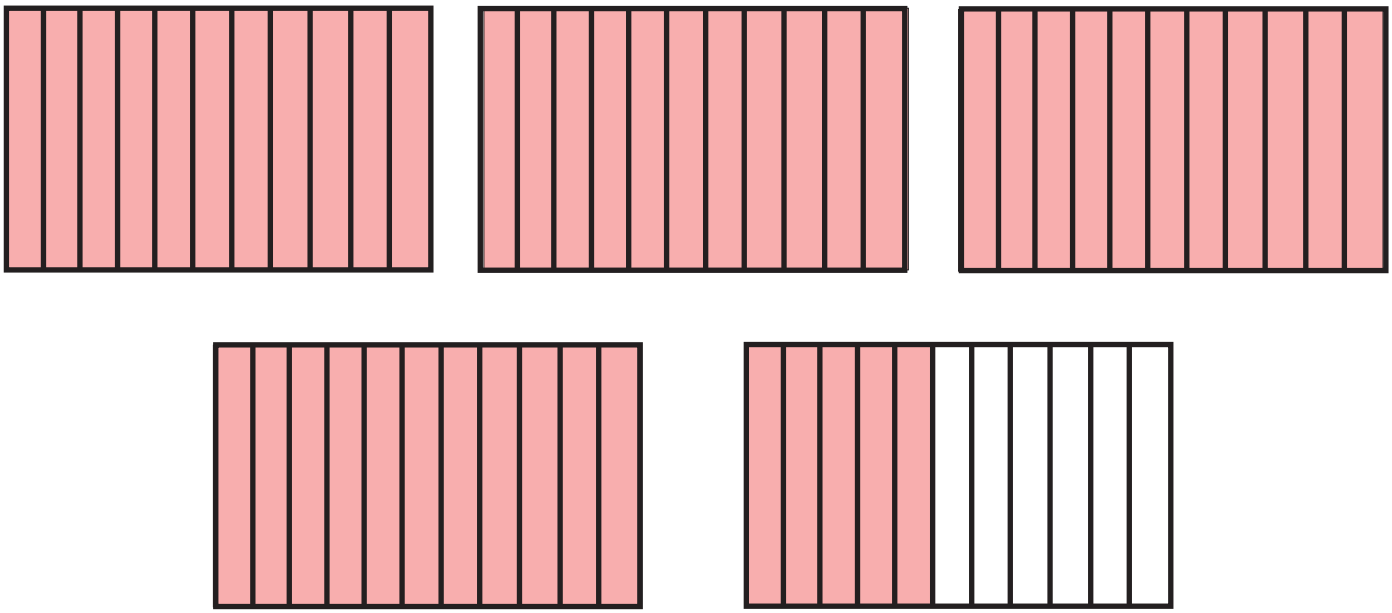

$4\frac{5}{11}$ or $\frac{49}{11}$

© ThuVienTiengAnh.Com

Name _____ Date _____

Tape Diagram Displays

Directions: Cut the cards and review the fractional amount each card represents.

Card C

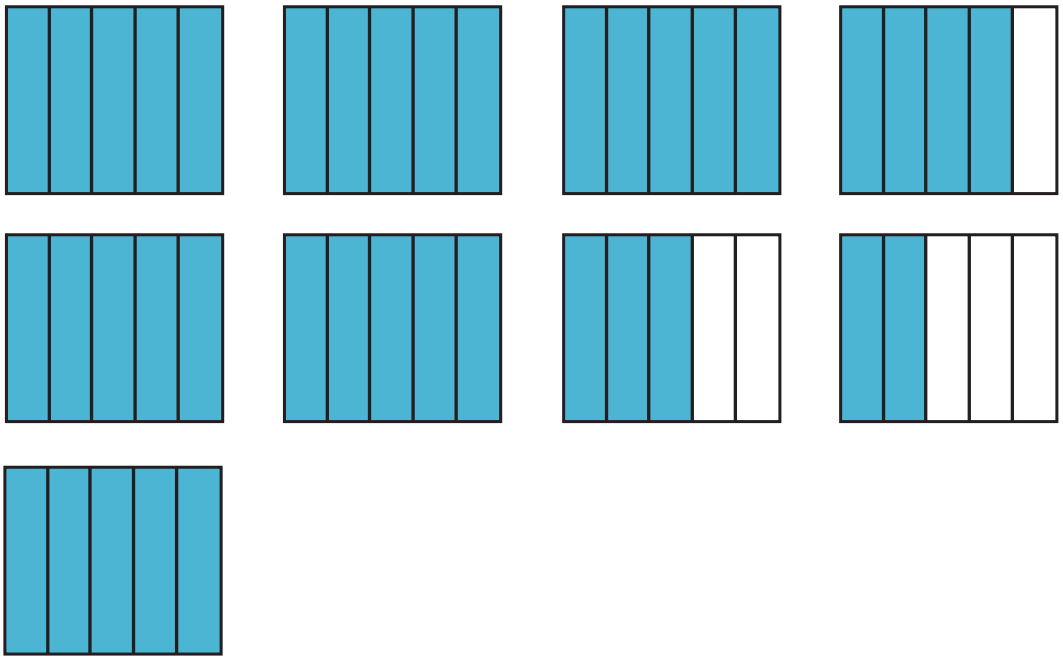

$7\frac{4}{5}$ or $\frac{39}{5}$

Card D

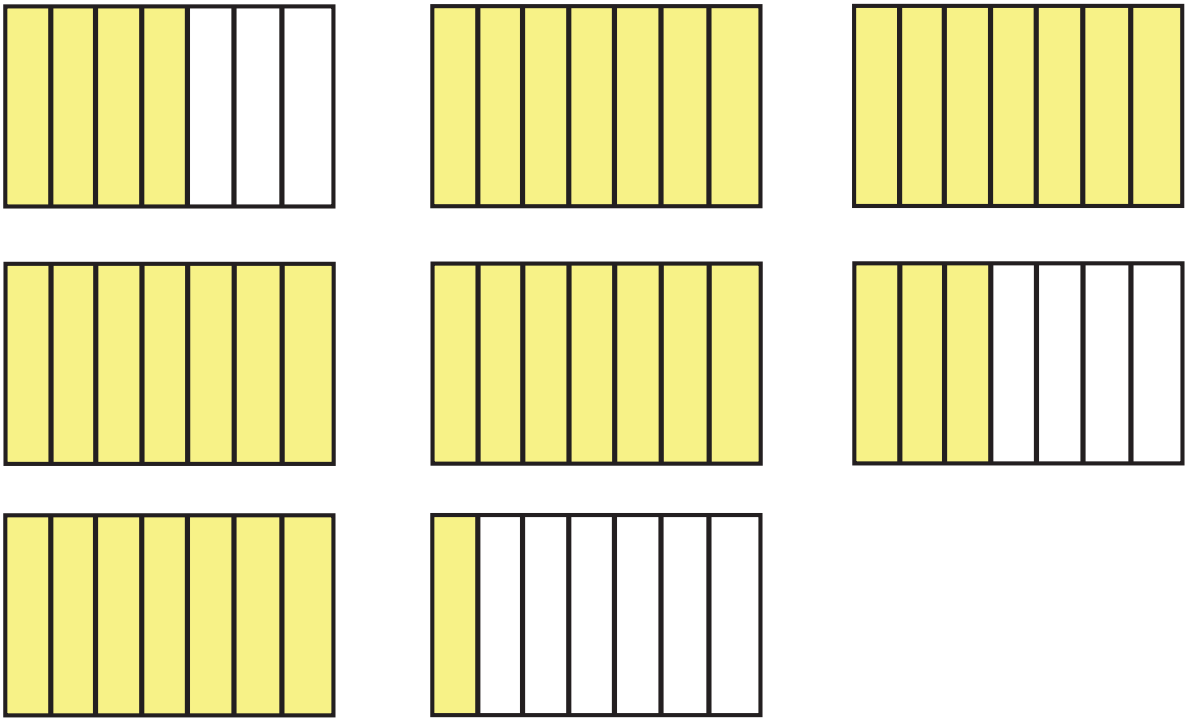

$6\frac{1}{7}$ or $\frac{43}{7}$

© ThuVienTiengAnh.Com

Name _____ Date _____

Tape Diagram Displays

Directions: Cut the cards and review the fractional amount each card represents.

Card E

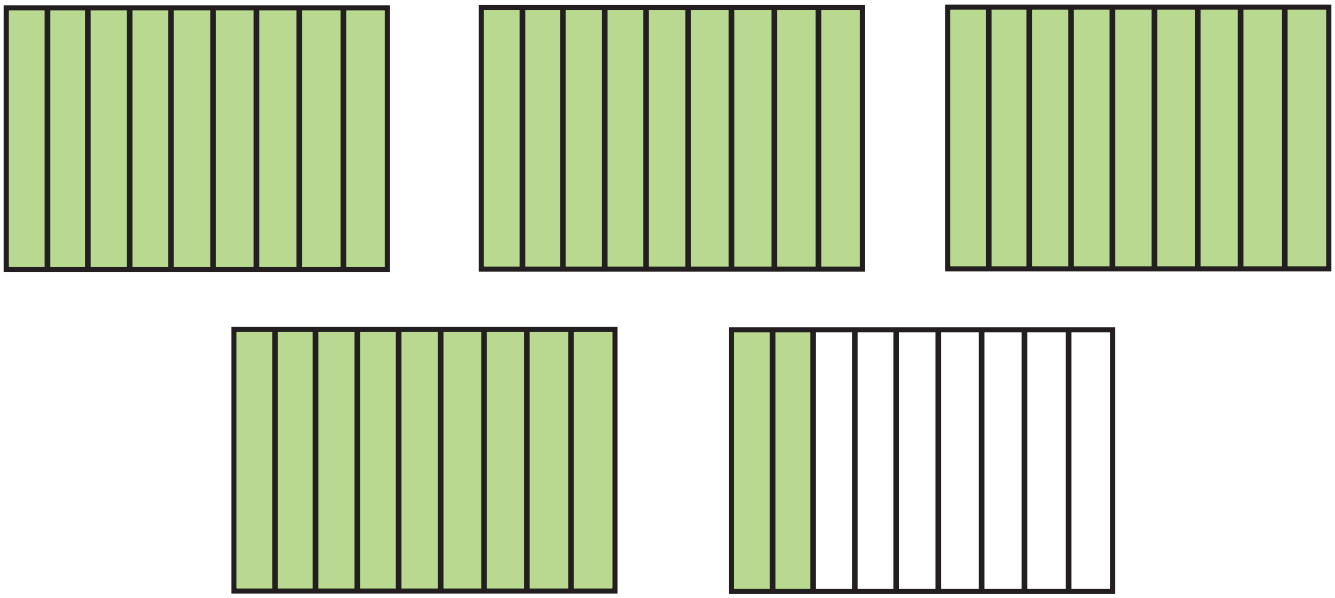

$4\frac{2}{9}$ or $\frac{38}{9}$

Card F

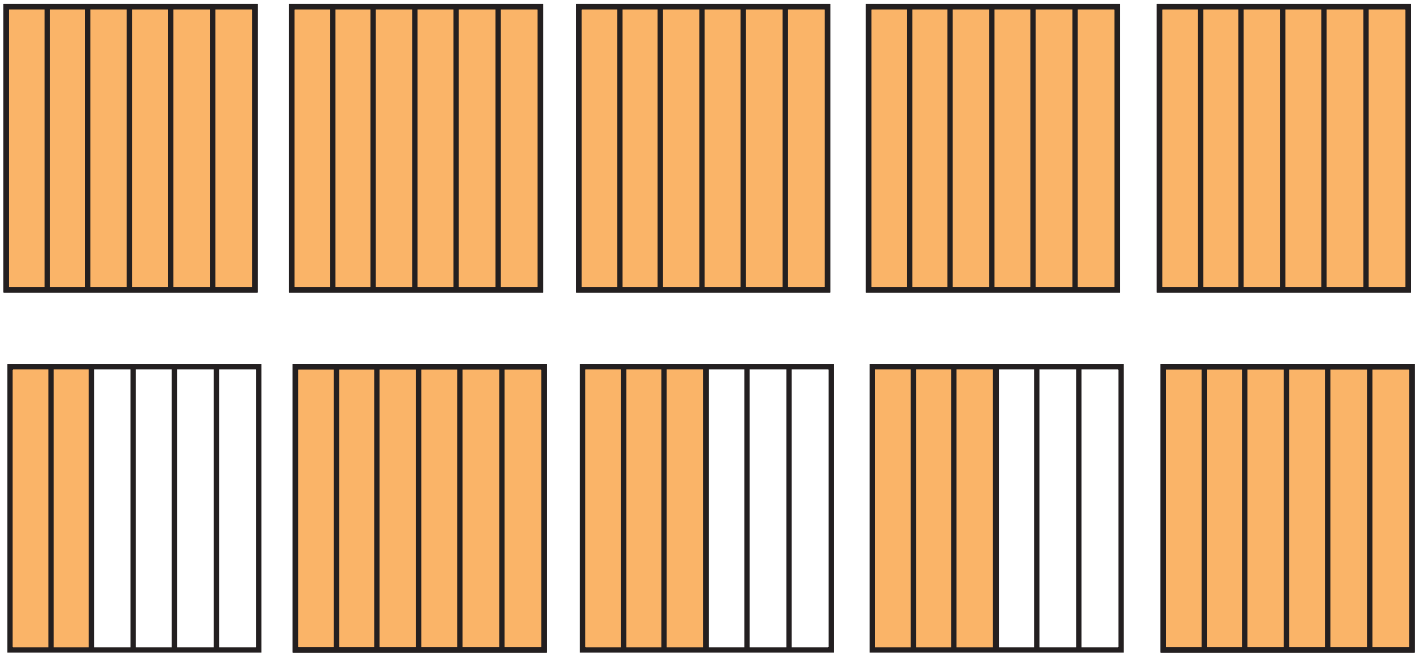

$8\frac{2}{6}$ or $\frac{50}{6}$

© ThuVienTiengAnh.Com