Name: _____ Date: _____

Answer Key

Subtraction on the Farm

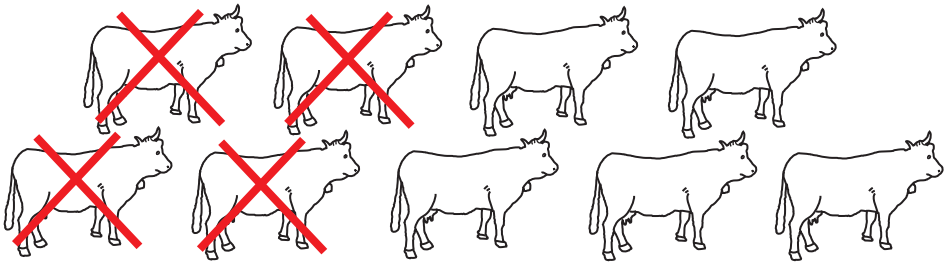

Count all the animals in the group. Cross out the animals in each group to show how many you are subtracting. Count how many are left and write the answer.

9 - 4 = 5

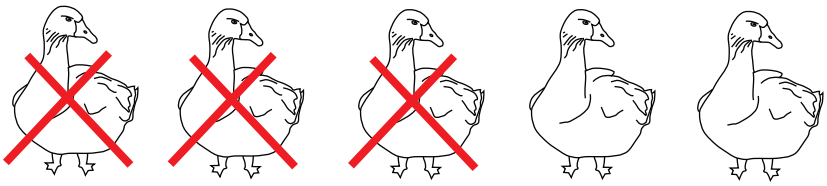

5 - 3 = 2

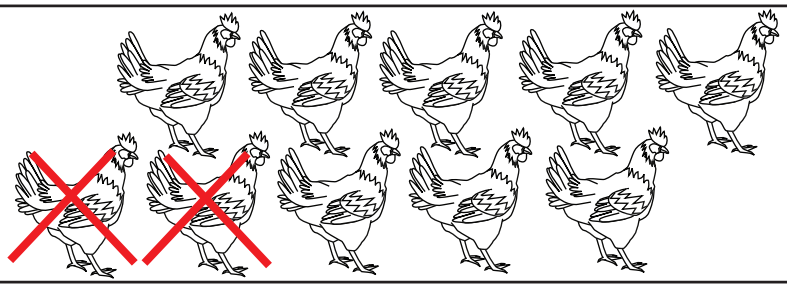

10 - 2 = 8

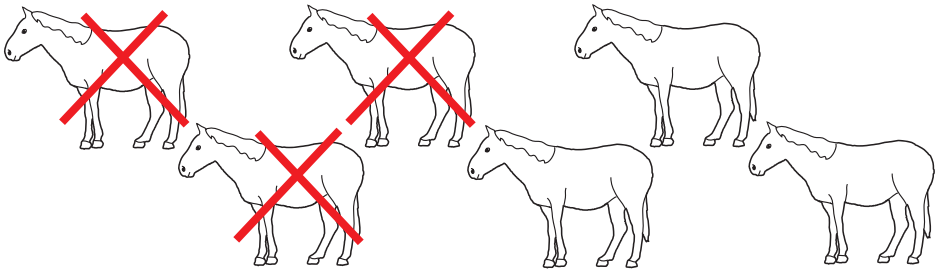

6 - 3 = 3

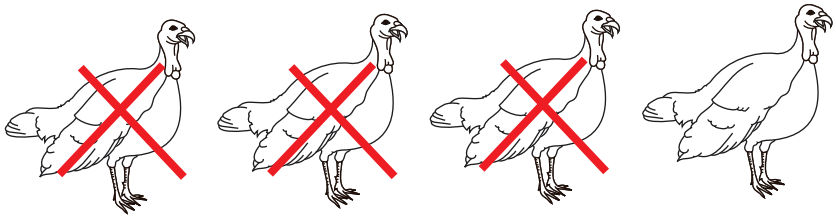

4 - 3 = 1

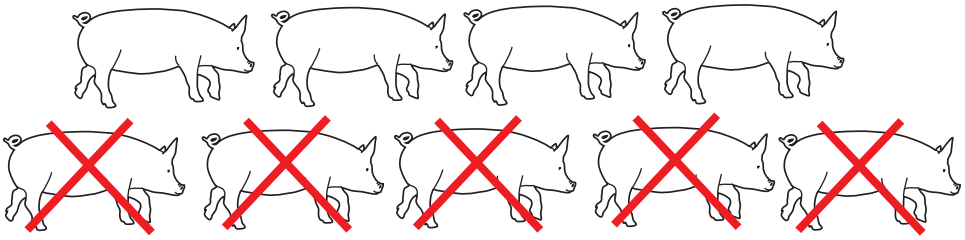

9 - 5 = 4

© ThuVienTiengAnh.Com